Численное выражение дробей Имя:

**Запишите заштрихованную сумму дробью.**

1) 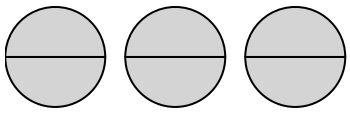

2) 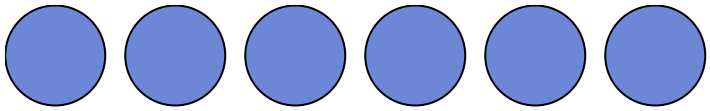

3) 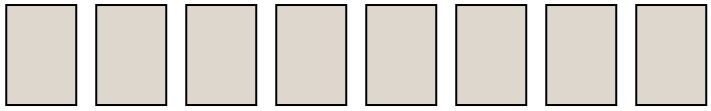

4) 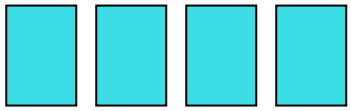

5) 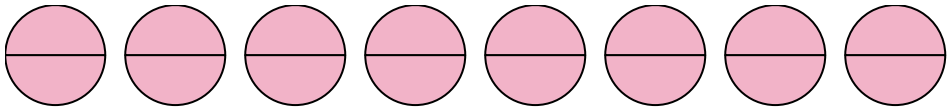

6) 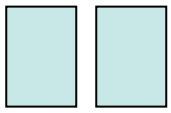

7) 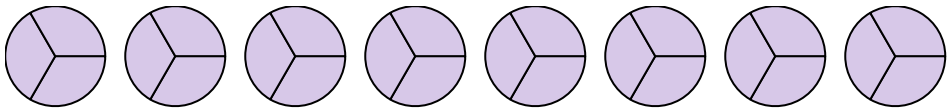

8) 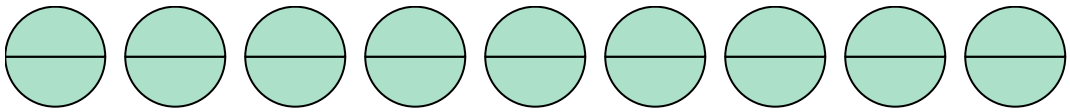

9) 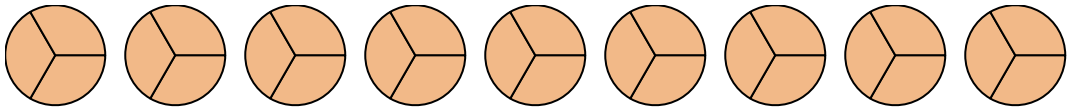

10) 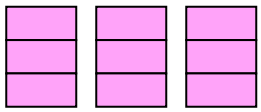

11) 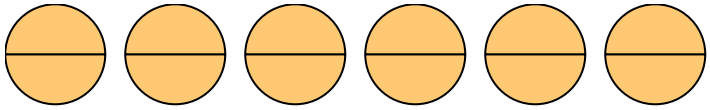

12) 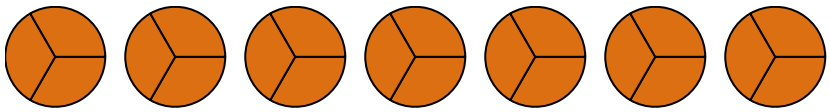

13) 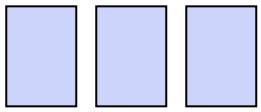

14) 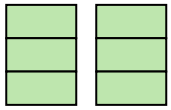

**Ответы**

1. _____
2. _____
3. _____
4. _____
5. _____
6. _____
7. _____
8. _____
9. _____
10. _____
11. _____
12. _____
13. _____
14. _____



| | | | | | | | | | | |
|---|---|---|---|---|---|---|---|---|---|---|
| 1-10 | 93 | 86 | 79 | 71 | 64 | 57 | 50 | 43 | 36 | 29 |
| 11-14 | 21 | 14 | 7 | 0 | | | | | | |

Численное выражение дробей

Имя: **Ключ к правильным ответам**

**Запишите заштрихованную сумму дробью.**

1) 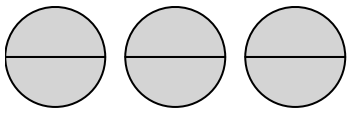

2) 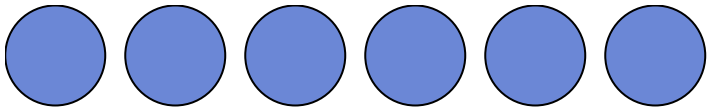

3) 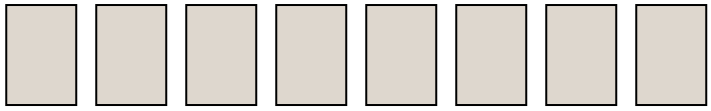

4) 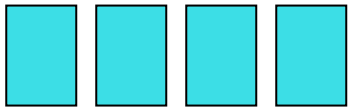

5) 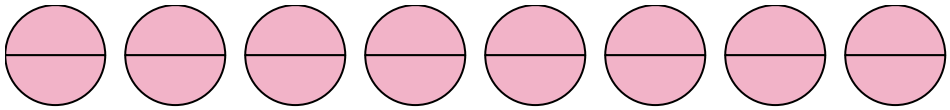

6) 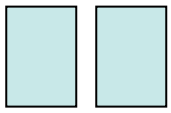

7) 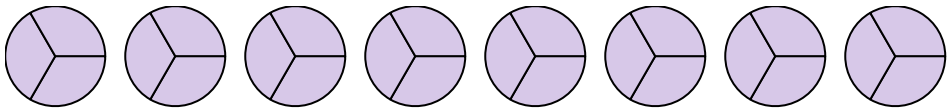

8) 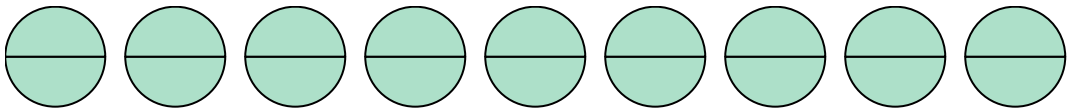

9) 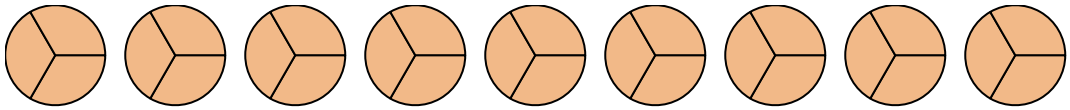

10) 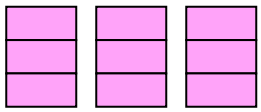

11) 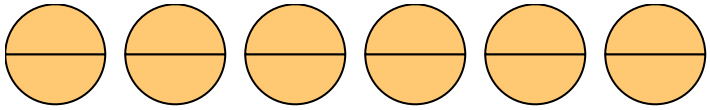

12) 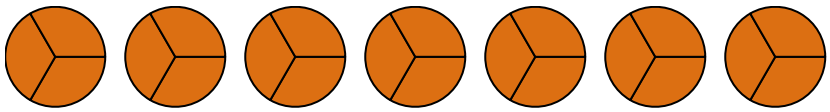

13) 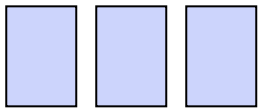

14) 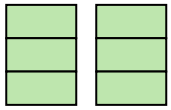

## Ответы

1. $^{6}/_{2}$
2. $^{6}/_{1}$
3. $^{8}/_{1}$
4. $^{4}/_{1}$
5. $^{16}/_{2}$
6. $^{2}/_{1}$
7. $^{24}/_{3}$
8. $^{18}/_{2}$
9. $^{27}/_{3}$
10. $^{9}/_{3}$
11. $^{12}/_{2}$
12. $^{21}/_{3}$
13. $^{3}/_{1}$
14. $^{6}/_{3}$



| | | | | | | | | | | |
|---|---|---|---|---|---|---|---|---|---|---|
| 1-10 | 93 | 86 | 79 | 71 | 64 | 57 | 50 | 43 | 36 | 29 |
| 11-14 | 21 | 14 | 7 | 0 | | | | | | |