Площадь(по половинчатым блокам) Имя:

Определите площадь закрашенных фигур. Каждый блок равен 1 единице в квадрате (u^2).

1)

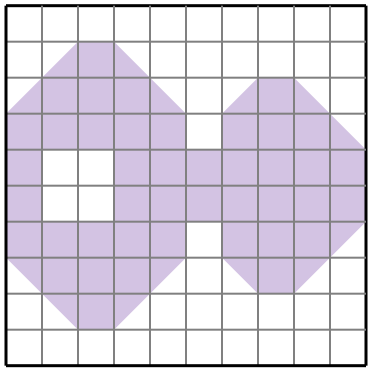

2)

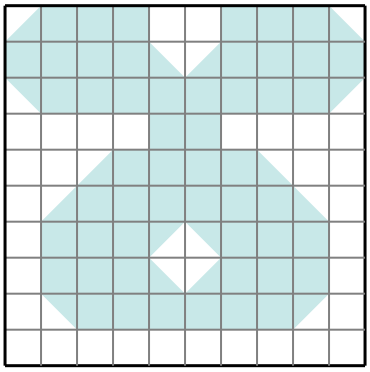

3)

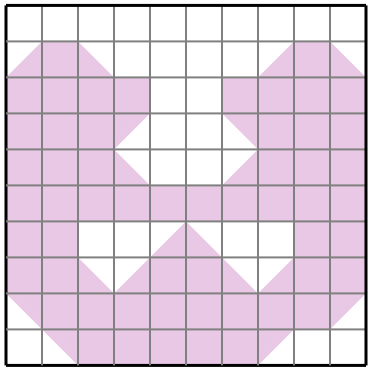

4)

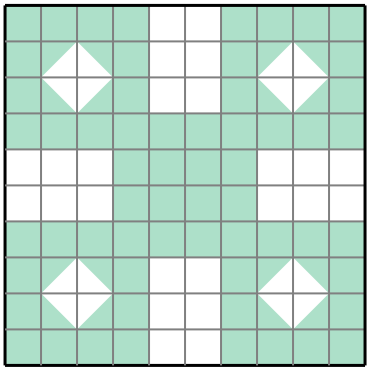

5)

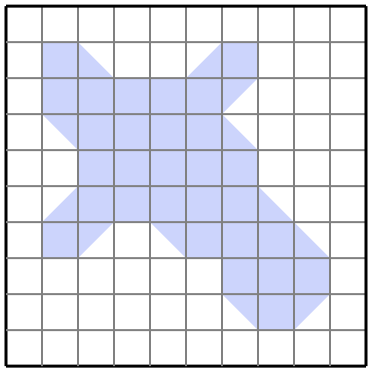

6)

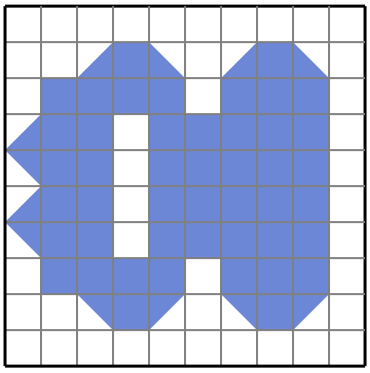

7)

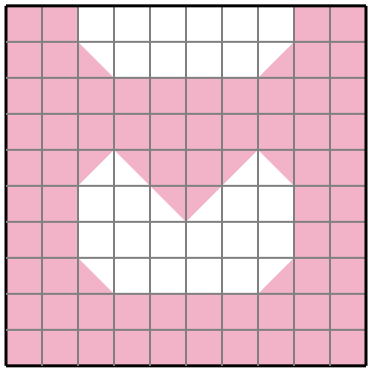

8)

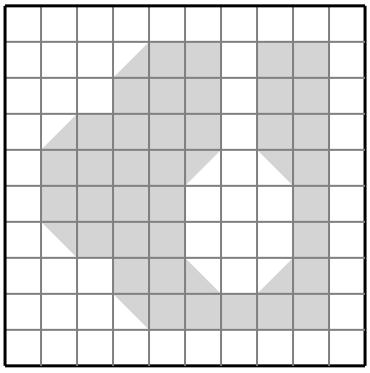

Ответы

1. _____
2. _____
3. _____
4. _____
5. _____
6. _____
7. _____
8. _____

1-8	88	75	63	50	38	25	13	0

Площадь(по половинчатым блокам) Имя: **Ключ к правильным ответам**

Определите площадь закрашенных фигур. Каждый блок равен 1 единице в квадрате (u^2).

1)

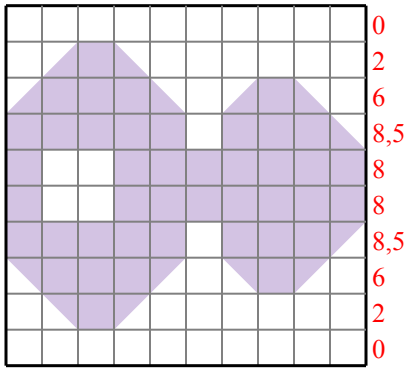

2)

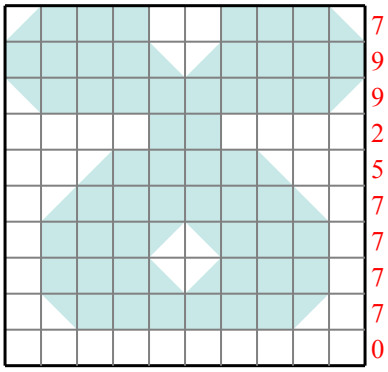

3)

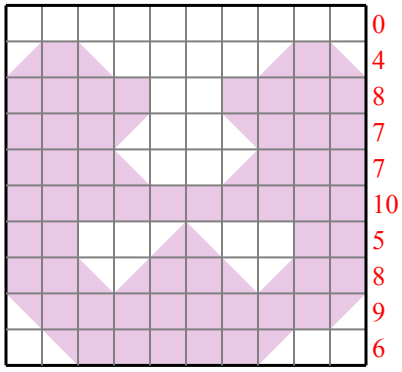

4)

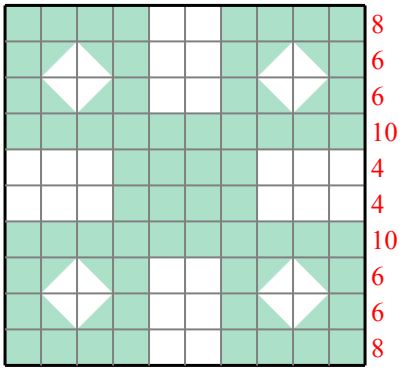

5)

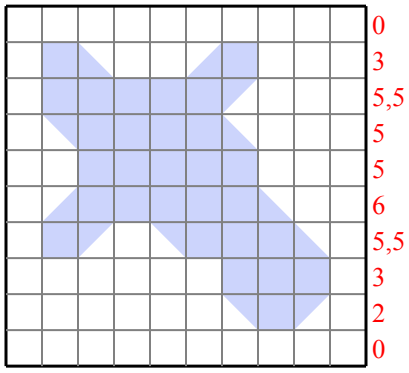

6)

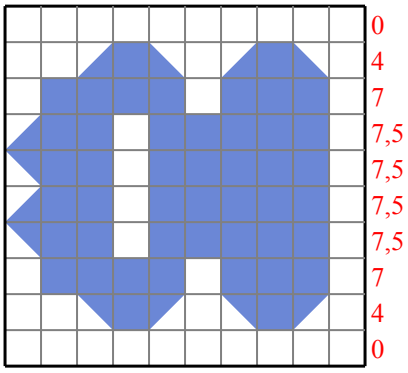

7)

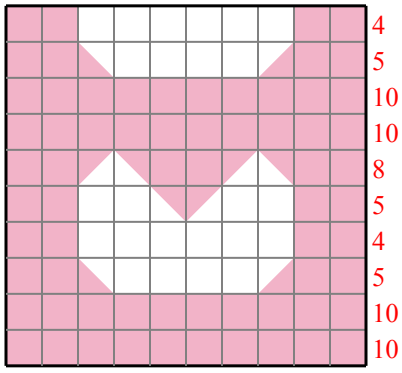

8)

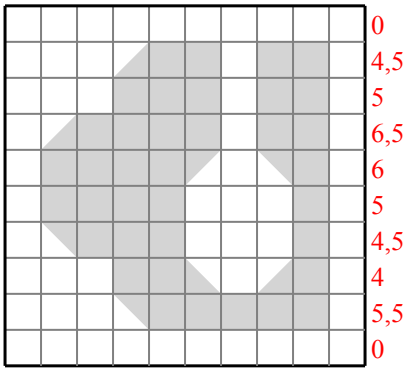

Ответы

1. **49 u^2**
2. **60 u^2**
3. **64 u^2**
4. **68 u^2**
5. **35 u^2**
6. **52 u^2**
7. **71 u^2**
8. **41 u^2**

1-8	88	75	63	50	38	25	13	0