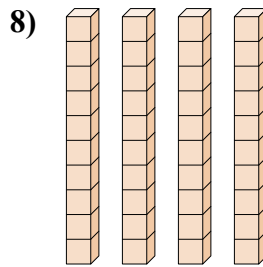
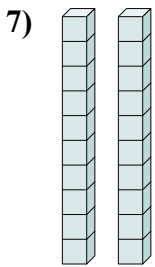
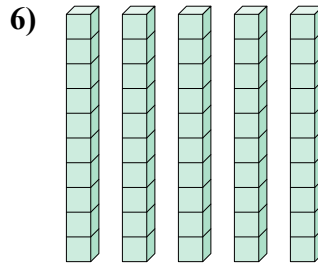
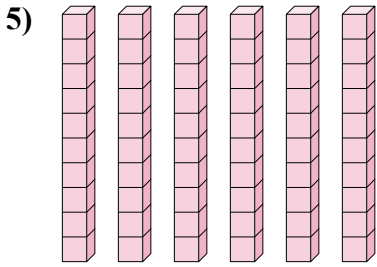
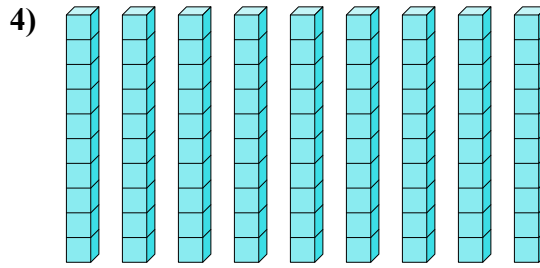
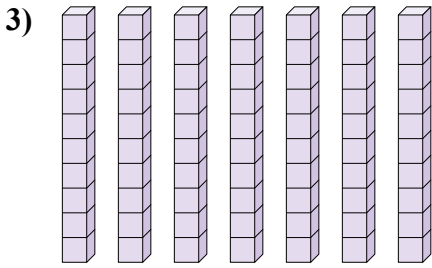
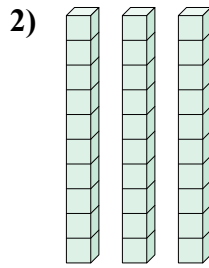
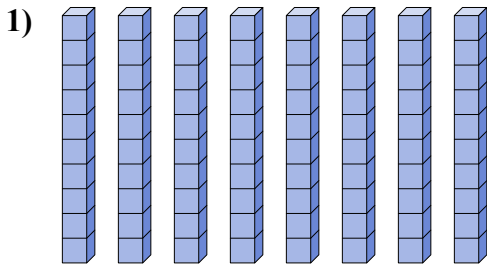




Найдите количество десятков. Затем определите общее число маленьких блоков.

ОТВЕТЫ



1. \_\_\_\_\_

2. \_\_\_\_\_

3. \_\_\_\_\_

4. \_\_\_\_\_

5. \_\_\_\_\_

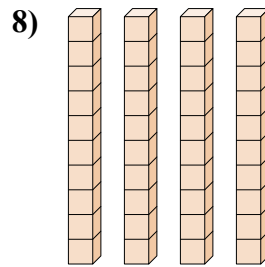
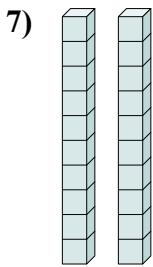
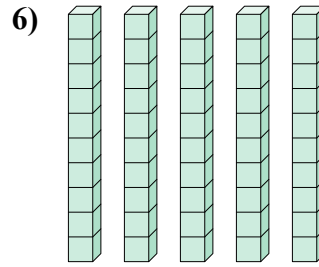
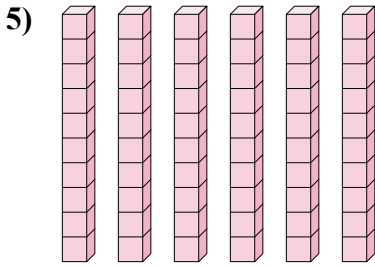
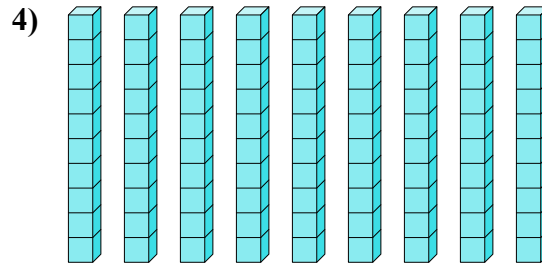
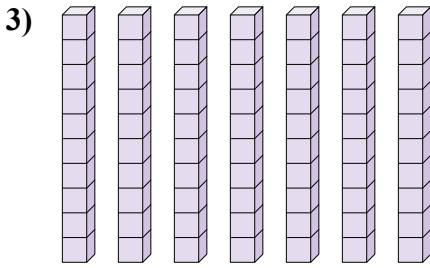

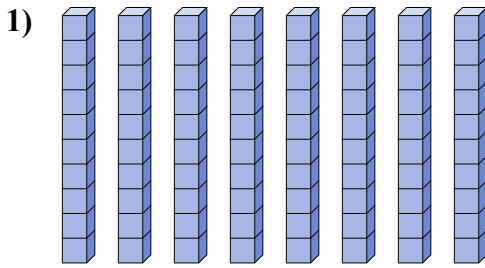
6. \_\_\_\_\_

7. \_\_\_\_\_

8. \_\_\_\_\_



Найдите количество десятков. Затем определите общее число маленьких блоков.



**ОТВЕТЫ**

- 1. 8      80
- 2. 3      30
- 3. 7      70
- 4. 9      90
- 5. 6      60
- 6. 5      50
- 7. 2      20
- 8. 4      40