Подсчет фигур

Имя:

Подсчитайте количество данных фигур

1)

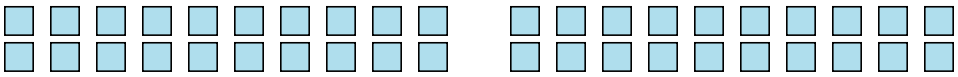

2)

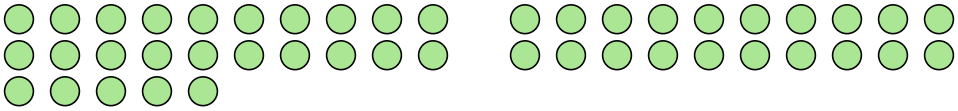

3)

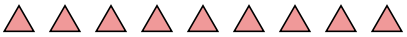

4)

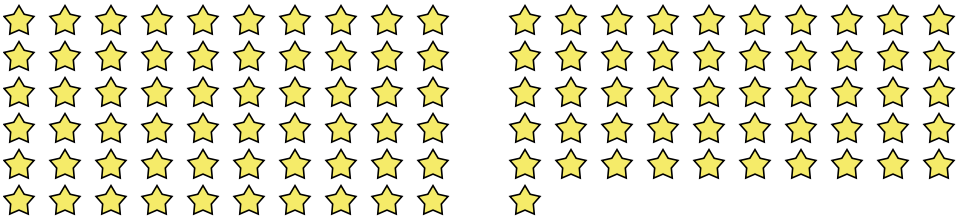

5)

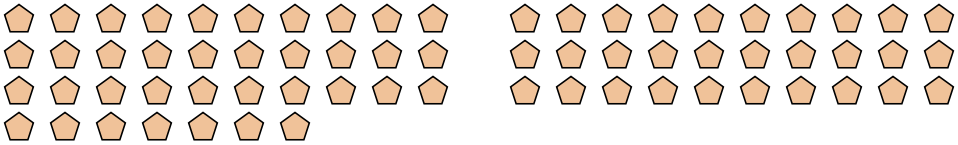

Ответы

1. _____

2. _____

3. _____

4. _____

5. _____

1-5	80	60	40	20	0

Подсчет фигур

Имя: Ключ к правильным ответам

Подсчитайте количество данных фигур

1) 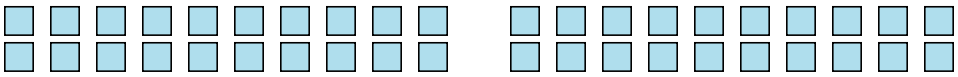

2) 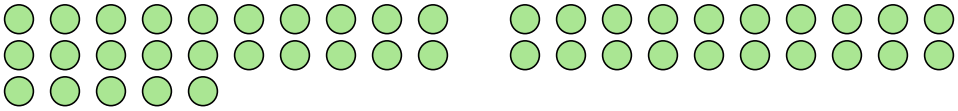

3) 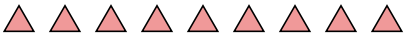

4) 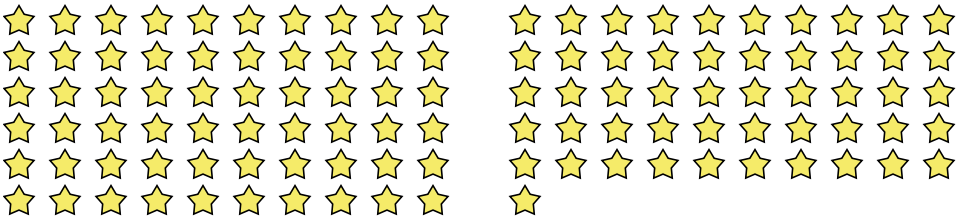

5) 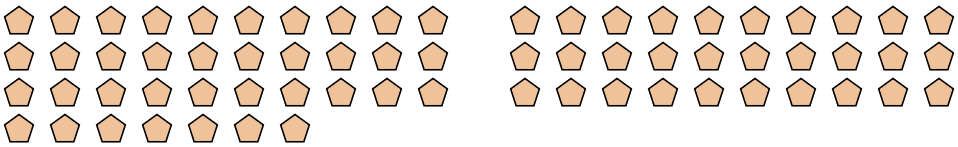

Ответы

1. 40
2. 45
3. 9
4. 111
5. 67

1-5	80	60	40	20	0