Определение значения дроби по блокам Имя:

Используйте блок слева для нахождения значения наборов блоков справа.

1) 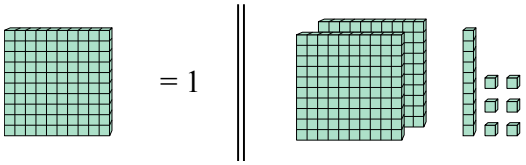

2) 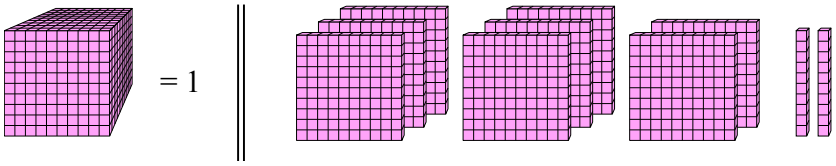

3) 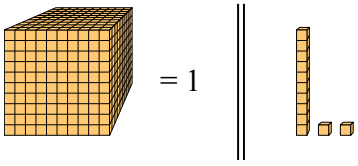

4) 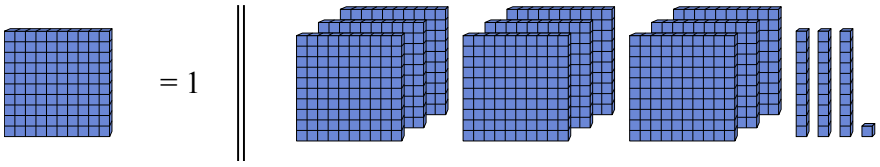

5) 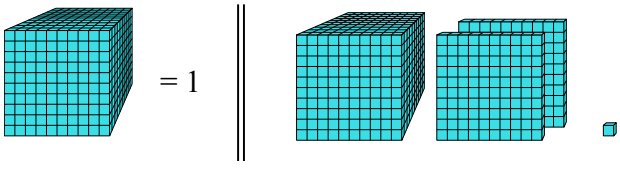

6) 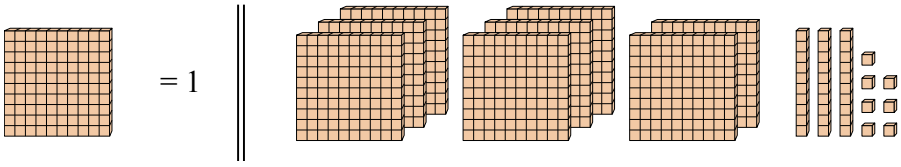

7) 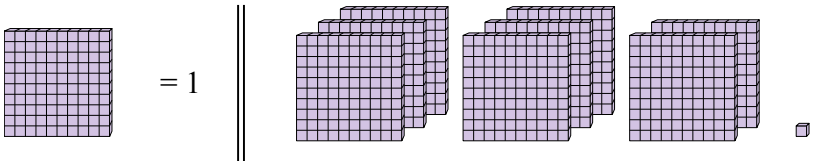

8) 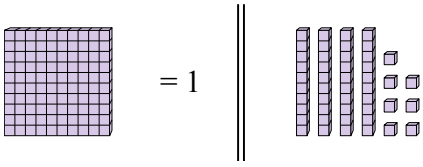

9) 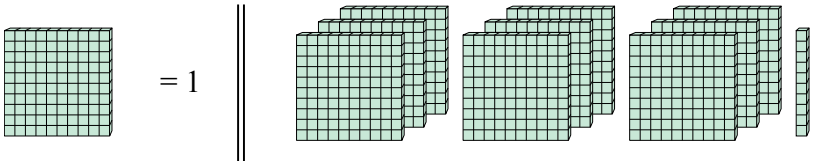

10) 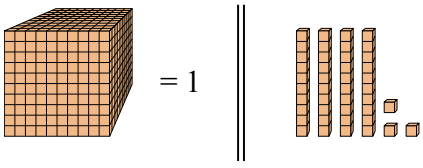

Ответы

1. _____
2. _____
3. _____
4. _____
5. _____
6. _____
7. _____
8. _____
9. _____
10. _____

1-10	90	80	70	60	50	40	30	20	10	0

Определение значения дроби по блокам Имя: Ключ к правильным ответам

Используйте блок слева для нахождения значения наборов блоков справа.

1) 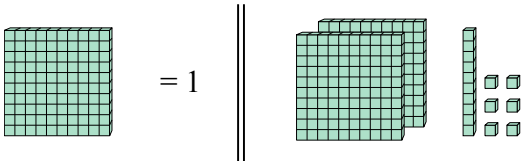

2) 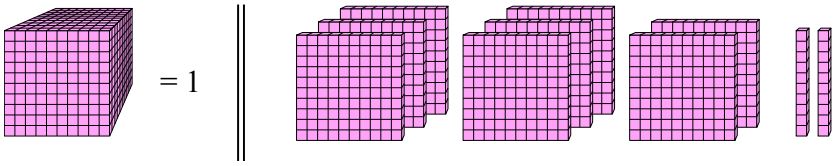

3) 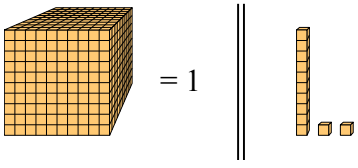

4) 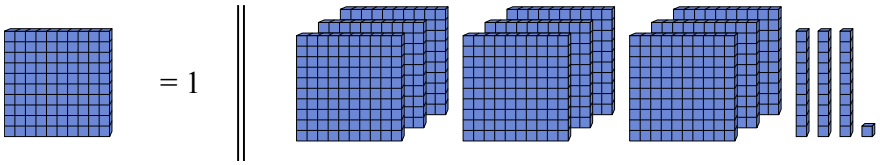

5) 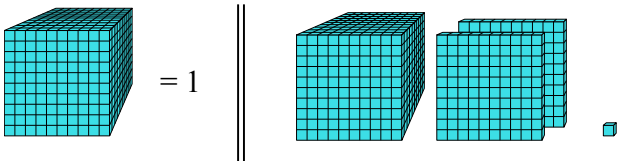

6) 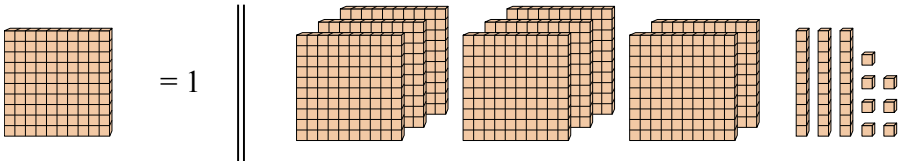

7) 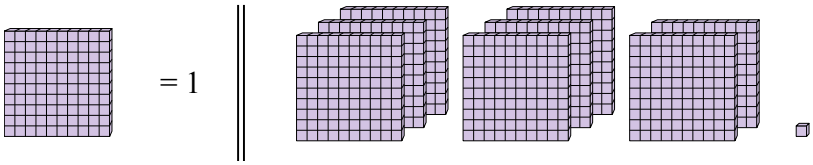

8) 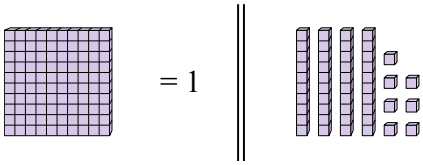

9) 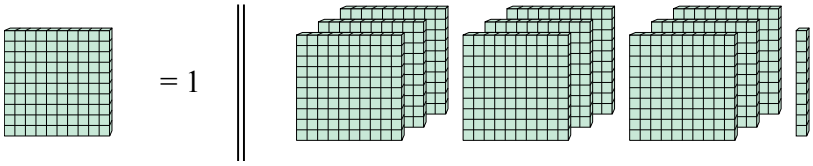

10) 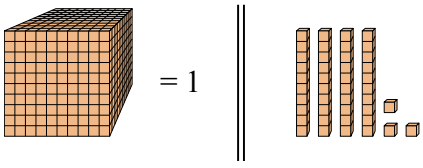

Ответы

1. **2,16**
2. **0,82**
3. **0,012**
4. **9,31**
5. **1,201**
6. **8,37**
7. **8,01**
8. **0,47**
9. **9,1**
10. **0,043**

1-10	90	80	70	60	50	40	30	20	10	0