Численное выражение дробей Имя:

Запишите заштрихованную сумму дробью.

об)
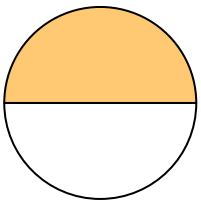

1)
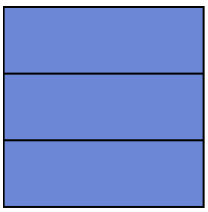

2)
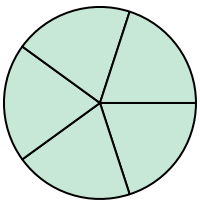

3)
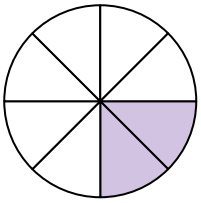

4)
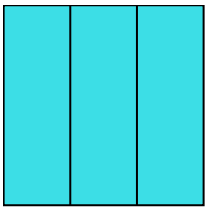

5)
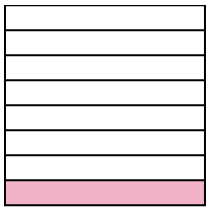

6)
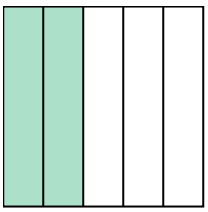

7)
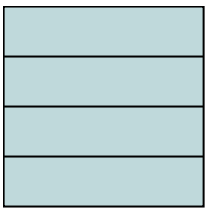

8)
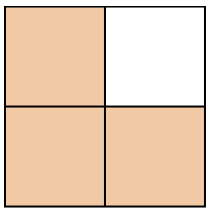

9)
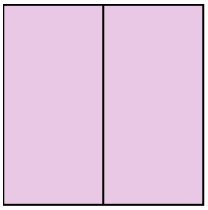

10)
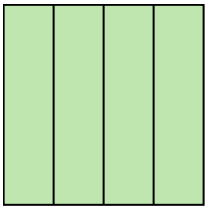

11)
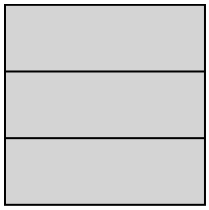

12)
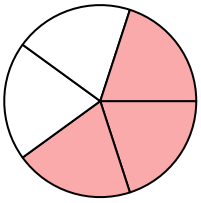

13)
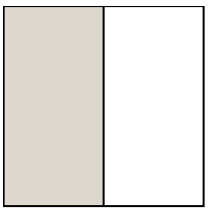

14)
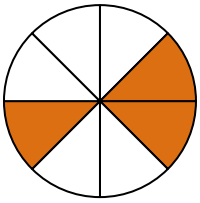

Ответы

об. $\frac{1}{2}$

1. _____
2. _____
3. _____
4. _____
5. _____
6. _____
7. _____
8. _____
9. _____
10. _____
11. _____
12. _____
13. _____
14. _____

1-10	93	86	79	71	64	57	50	43	36	29
11-14	21	14	7	0						

Численное выражение дробей

Имя: **Ключ к правильным ответам**

Запишите заштрихованную сумму дробью.

об)
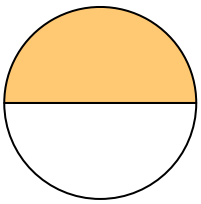

1)
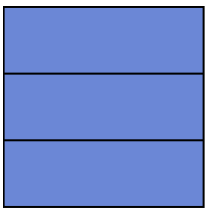

2)
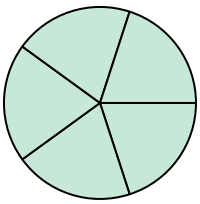

3)
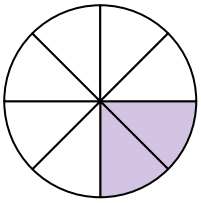

4)
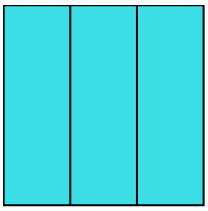

5)
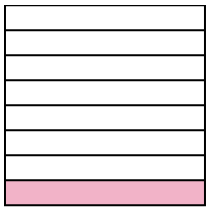

6)
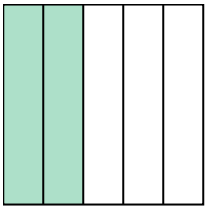

7)
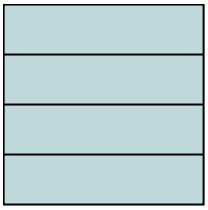

8)
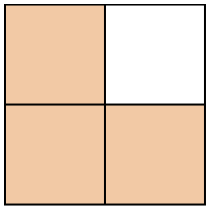

9)
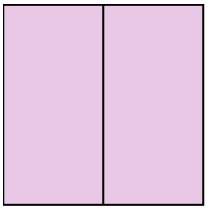

10)
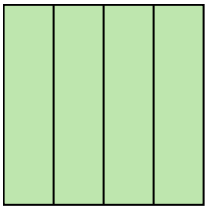

11)
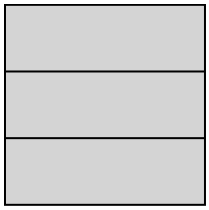

12)
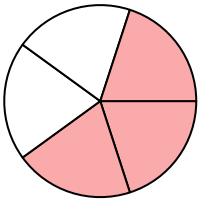

13)
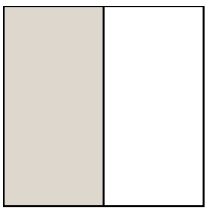

14)
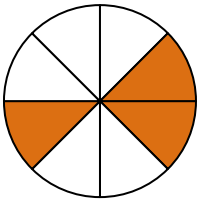

Ответы

об.	$\frac{1}{2}$
1.	$\frac{3}{3}$
2.	$\frac{5}{5}$
3.	$\frac{2}{8}$
4.	$\frac{3}{3}$
5.	$\frac{1}{8}$
6.	$\frac{2}{5}$
7.	$\frac{4}{4}$
8.	$\frac{3}{4}$
9.	$\frac{2}{2}$
10.	$\frac{4}{4}$
11.	$\frac{3}{3}$
12.	$\frac{3}{5}$
13.	$\frac{1}{2}$
14.	$\frac{3}{8}$

1-10	93	86	79	71	64	57	50	43	36	29
11-14	21	14	7	0						