Численное выражение дробей Имя:

Запишите заштрихованную сумму дробью.

об)
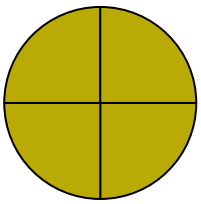

1)
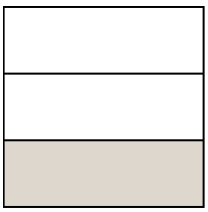

2)
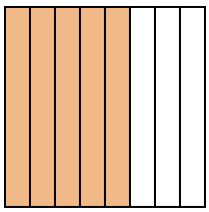

3)
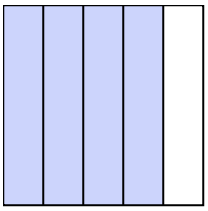

4)
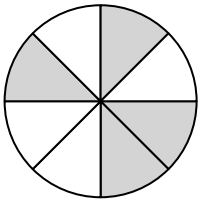

5)
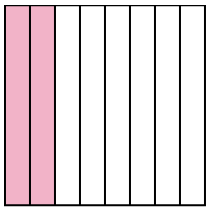

6)
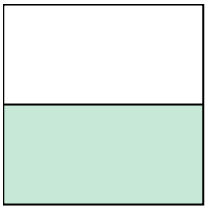

7)
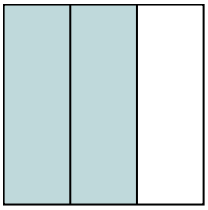

8)
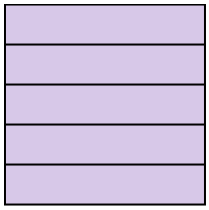

9)
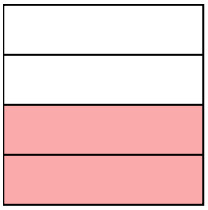

10)
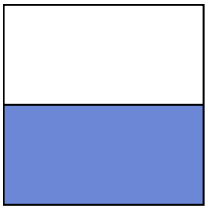

11)
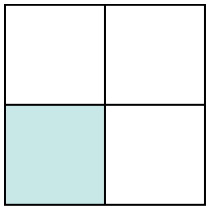

12)
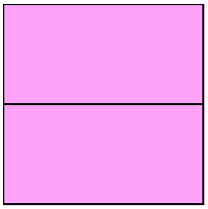

13)
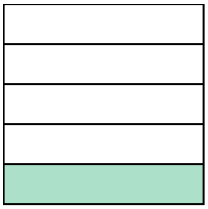

14)
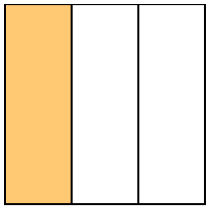

Ответы

об. $^{4}/_{4}$

1. _____
2. _____
3. _____
4. _____
5. _____
6. _____
7. _____
8. _____
9. _____
10. _____
11. _____
12. _____
13. _____
14. _____

1-10	93	86	79	71	64	57	50	43	36	29
11-14	21	14	7	0						

Численное выражение дробей

Имя:

Ключ к правильным ответам

Запишите заштрихованную сумму дробью.

об)

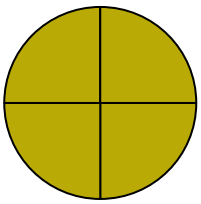

1)

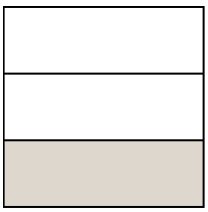

2)

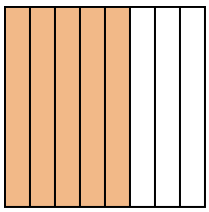

3)

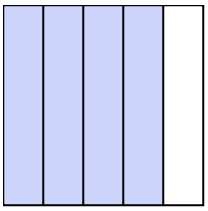

4)

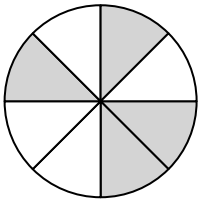

5)

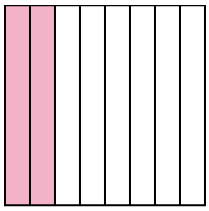

6)

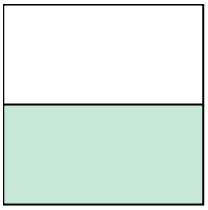

7)

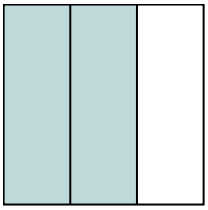

8)

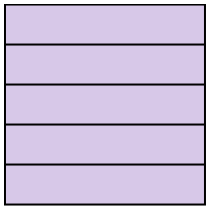

9)

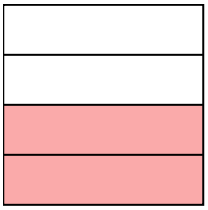

10)

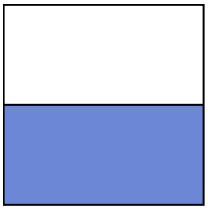

11)

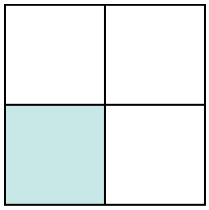

12)

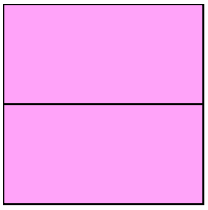

13)

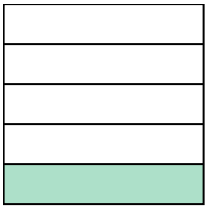

14)

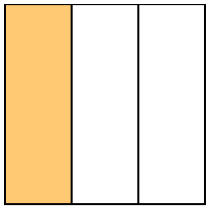

Ответы

об.	4/4
1.	1/3
2.	5/8
3.	4/5
4.	4/8
5.	2/8
6.	1/2
7.	2/3
8.	5/5
9.	2/4
10.	1/2
11.	1/4
12.	2/2
13.	1/5
14.	1/3

1-10	93	86	79	71	64	57	50	43	36	29
11-14	21	14	7	0						