Численное выражение дробей Имя:

**Запишите заштрихованную сумму дробью.**

об) 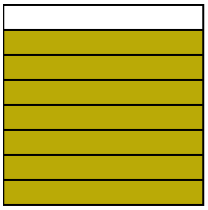

1) 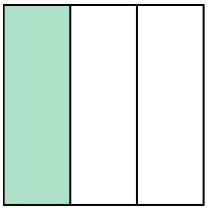

2) 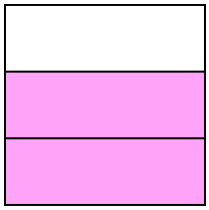

3) 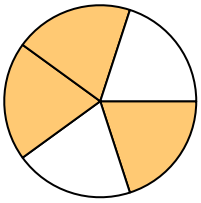

4) 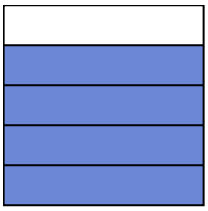

5) 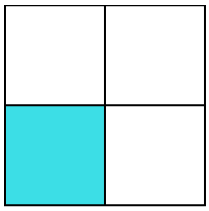

6) 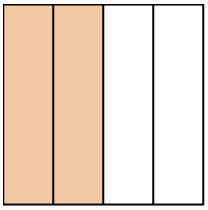

7) 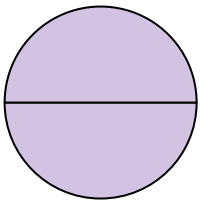

8) 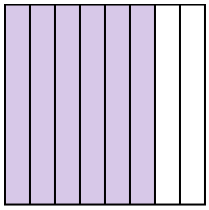

9) 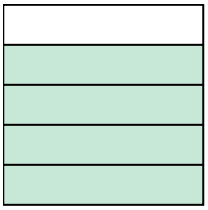

10) 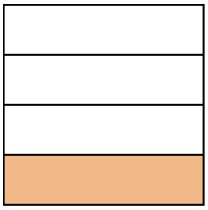

11) 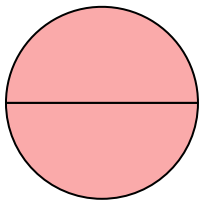

12) 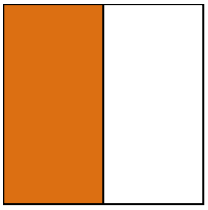

13) 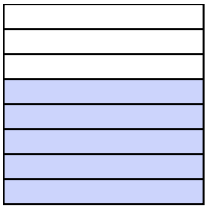

14) 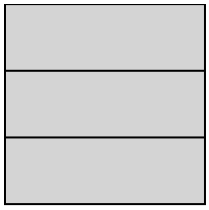

**Ответы**

об. $\frac{7}{8}$

1. _____
2. _____
3. _____
4. _____
5. _____
6. _____
7. _____
8. _____
9. _____
10. _____
11. _____
12. _____
13. _____
14. _____



| | | | | | | | | | | |
|---|---|---|---|---|---|---|---|---|---|---|
| 1-10 | 93 | 86 | 79 | 71 | 64 | 57 | 50 | 43 | 36 | 29 |
| 11-14 | 21 | 14 | 7 | 0 | | | | | | |

Численное выражение дробей

Имя: **Ключ к правильным ответам**

**Запишите заштрихованную сумму дробью.**

об)
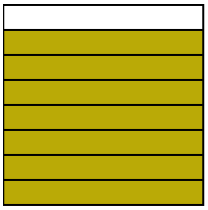

1)
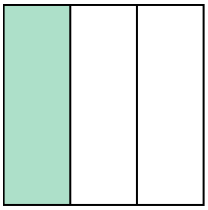

2)
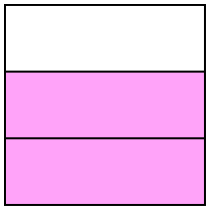

3)
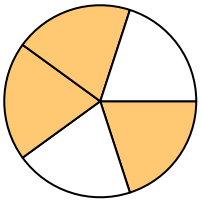

4)
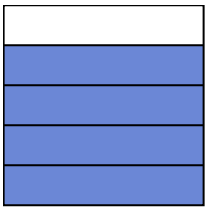

5)
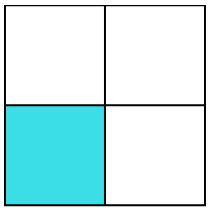

6)
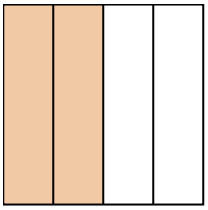

7)
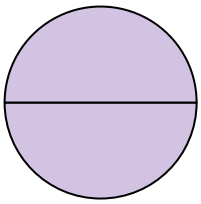

8)
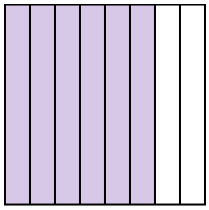

9)
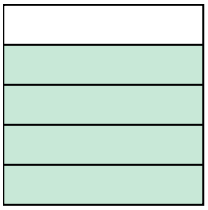

10)
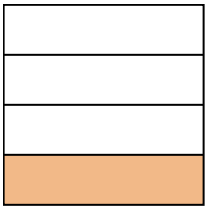

11)
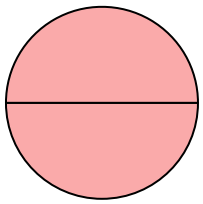

12)
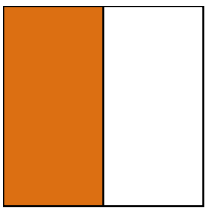

13)
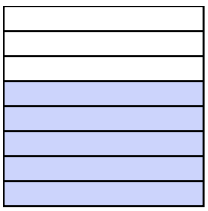

14)
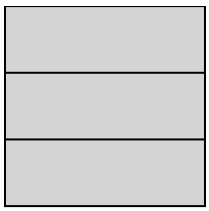

## Ответы

об. $\frac{7}{8}$

1. $\frac{1}{3}$

2. $\frac{2}{3}$

3. $\frac{3}{5}$

4. $\frac{4}{5}$

5. $\frac{1}{4}$

6. $\frac{2}{4}$

7. $\frac{2}{2}$

8. $\frac{6}{8}$

9. $\frac{4}{5}$

10. $\frac{1}{4}$

11. $\frac{2}{2}$

12. $\frac{1}{2}$

13. $\frac{5}{8}$

14. $\frac{3}{3}$



| | | | | | | | | | | |
|---|---|---|---|---|---|---|---|---|---|---|
| 1-10 | 93 | 86 | 79 | 71 | 64 | 57 | 50 | 43 | 36 | 29 |
| 11-14 | 21 | 14 | 7 | 0 | | | | | | |