Написание задач на умножение Имя:

Определите, как нужно изобразить численно данные задачи.

об)

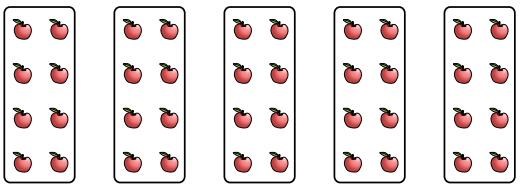

1)

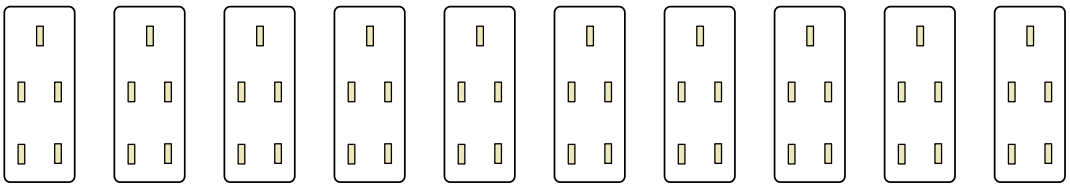

2)

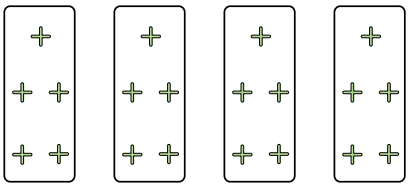

3)

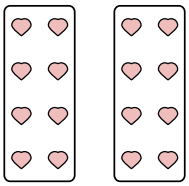

4)

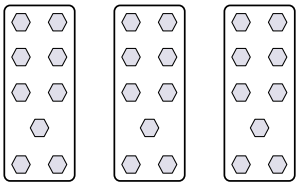

5)

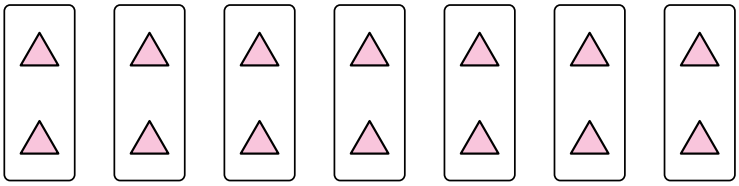

6)

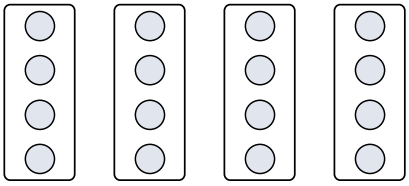

7)

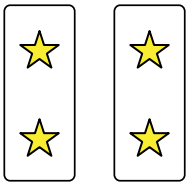

8)

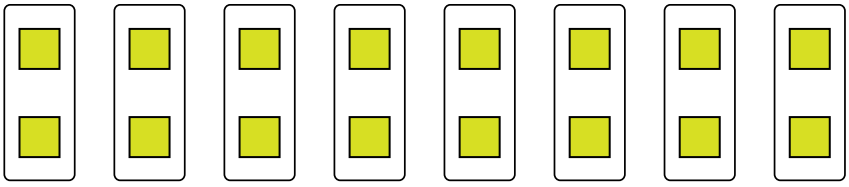

Ответы

об. **5×8=40**

1. _____

2. _____

3. _____

4. _____

5. _____

6. _____

7. _____

8. _____

1-8	88	75	63	50	38	25	13	0

Написание задач на умножение

Имя: Ключ к правильным ответам

Определите, как нужно изобразить численно данные задачи.

об)

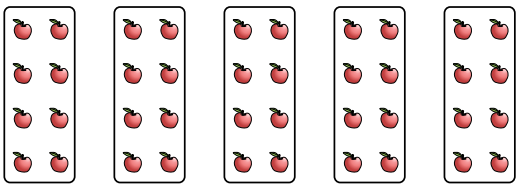

1)

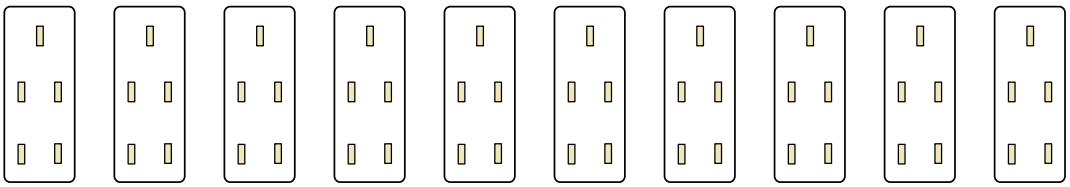

2)

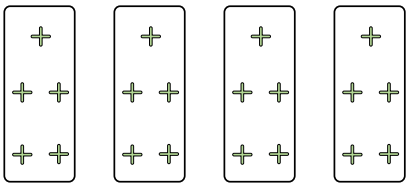

3)

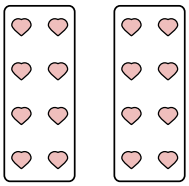

4)

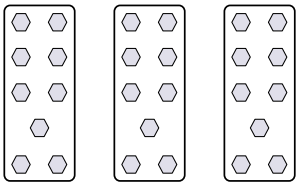

5)

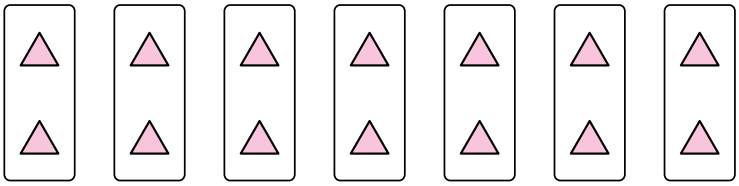

6)

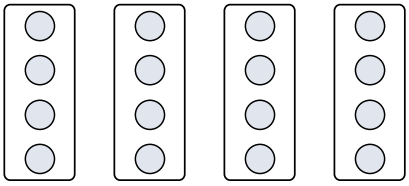

7)

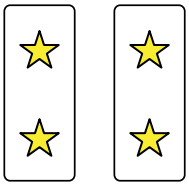

8)

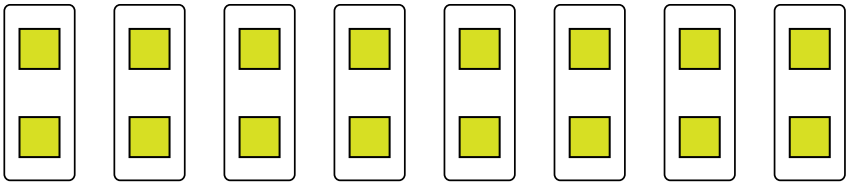

Ответы

об. 5×8=40

1. 10×5=50

2. 4×5=20

3. 2×8=16

4. 3×9=27

5. 7×2=14

6. 4×4=16

7. 2×2=4

8. 8×2=16

1-8	88	75	63	50	38	25	13	0