Написание задач на умножение Имя:

Определите, как нужно изобразить численно данные задачи.

об)

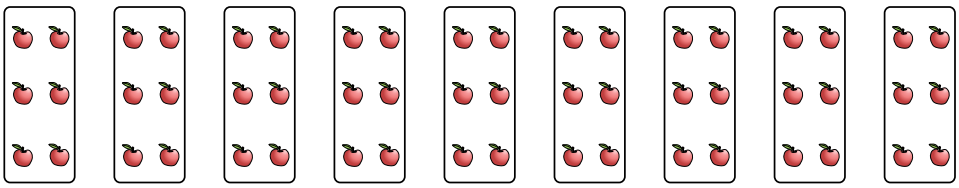

1)

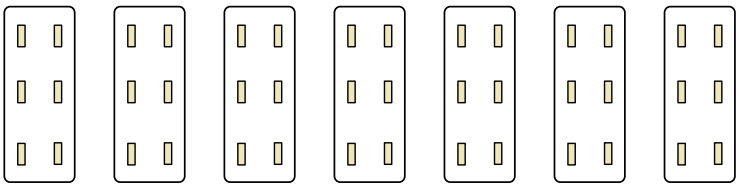

2)

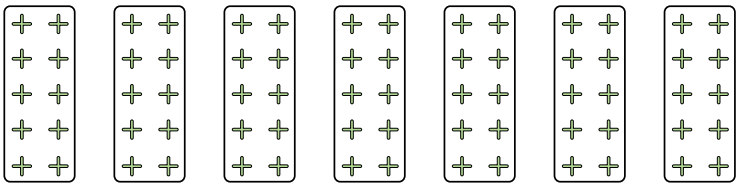

3)

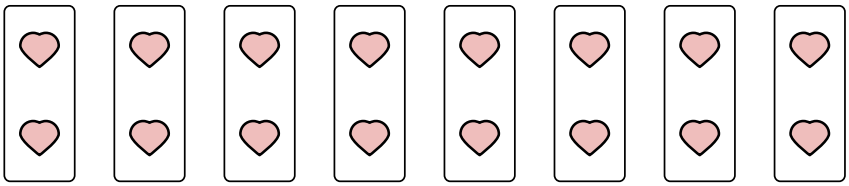

4)

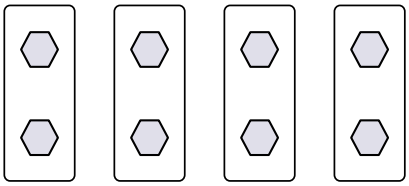

5)

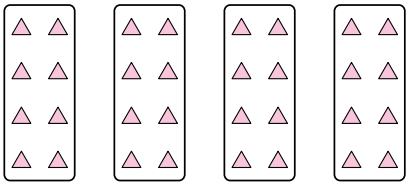

6)

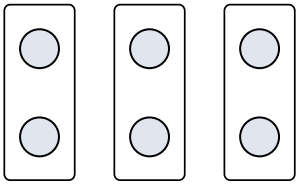

7)

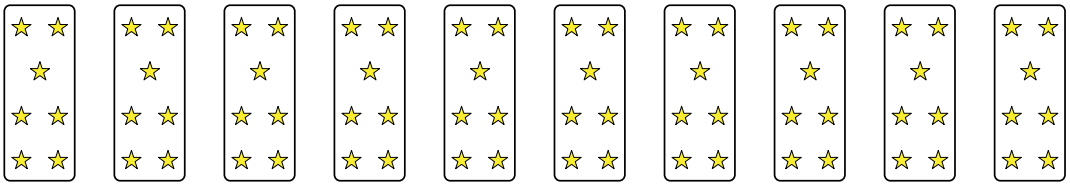

8)

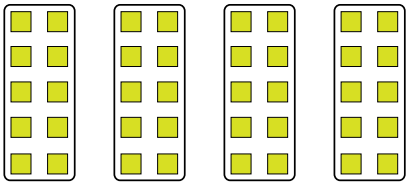

Ответы

об. 9×6=54

1. _____

2. _____

3. _____

4. _____

5. _____

6. _____

7. _____

8. _____

1-8	88	75	63	50	38	25	13	0

Написание задач на умножение

Имя: Ключ к правильным ответам

Определите, как нужно изобразить численно данные задачи.

об)

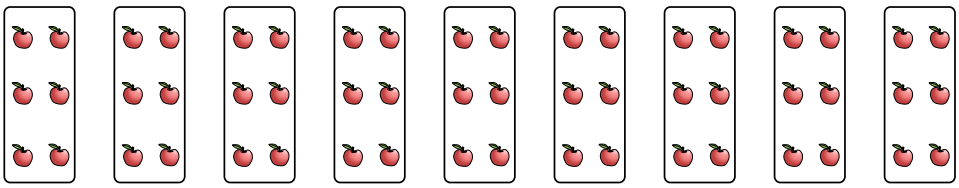

1)

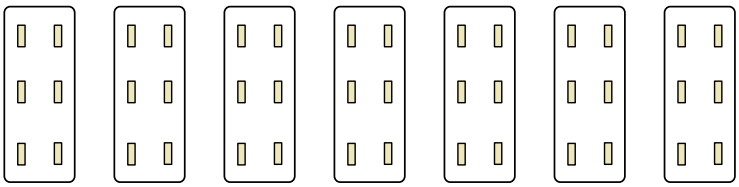

2)

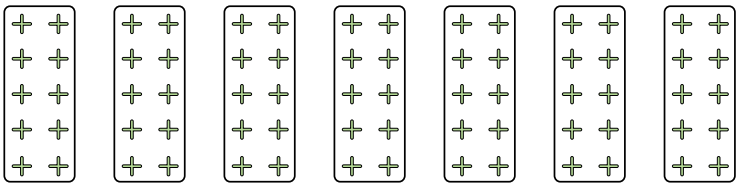

3)

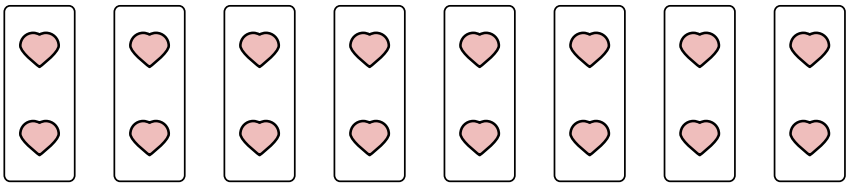

4)

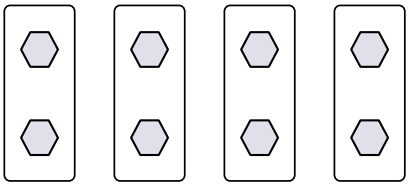

5)

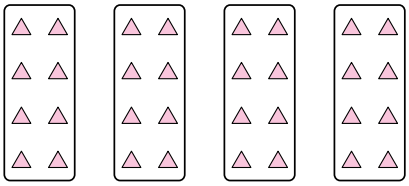

6)

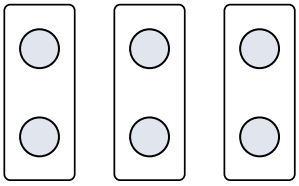

7)

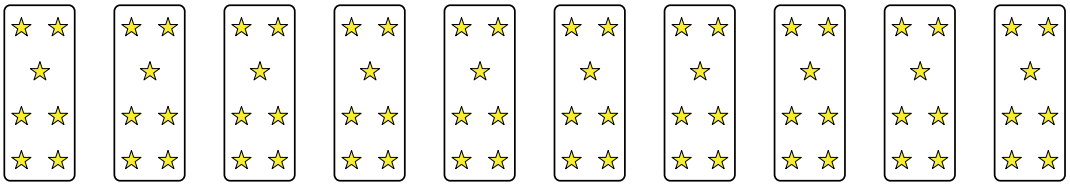

8)

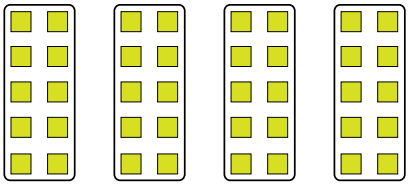

Ответы

об. 9×6=54

1. 7×6=42

2. 7×10=70

3. 8×2=16

4. 4×2=8

5. 4×8=32

6. 3×2=6

7. 10×7=70

8. 4×10=40

1-8	88	75	63	50	38	25	13	0