Написание задач на умножение Имя:

Определите, как нужно изобразить численно данные задачи.

об)

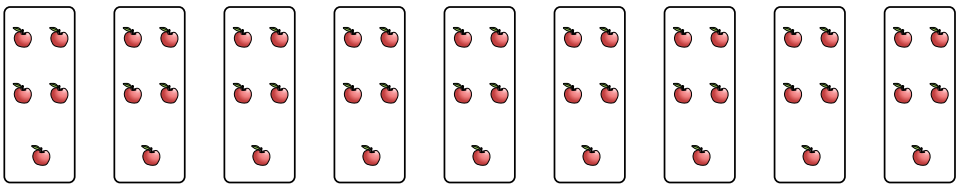

1)

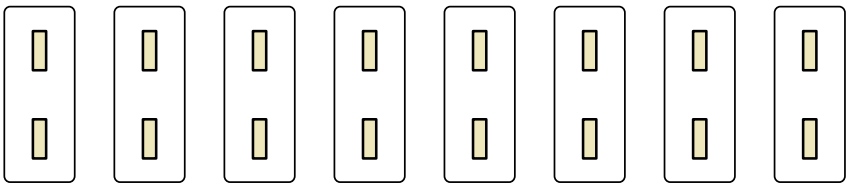

2)

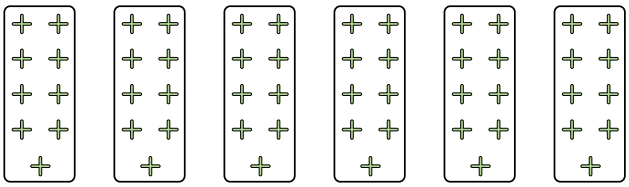

3)

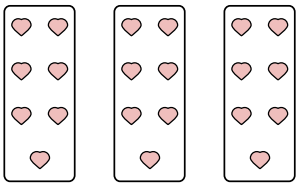

4)

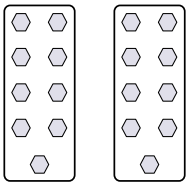

5)

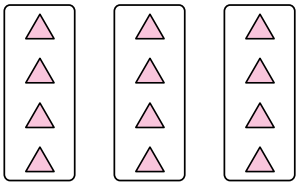

6)

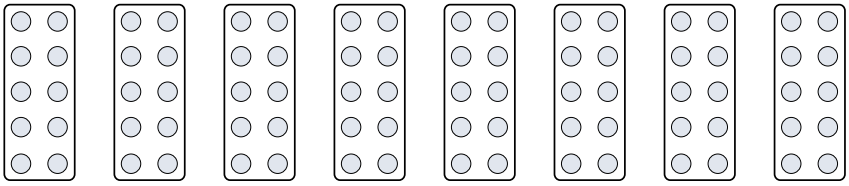

7)

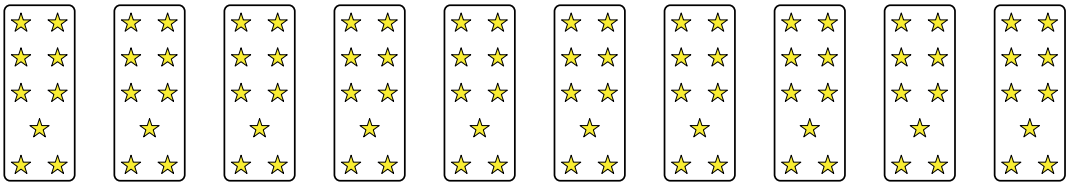

8)

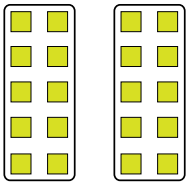

Ответы

об. 9×5=45

1. _____

2. _____

3. _____

4. _____

5. _____

6. _____

7. _____

8. _____

1-8	88	75	63	50	38	25	13	0

Написание задач на умножение

Имя: Ключ к правильным ответам

Определите, как нужно изобразить численно данные задачи.

об)

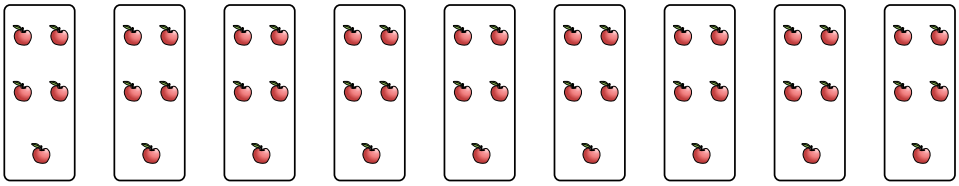

1)

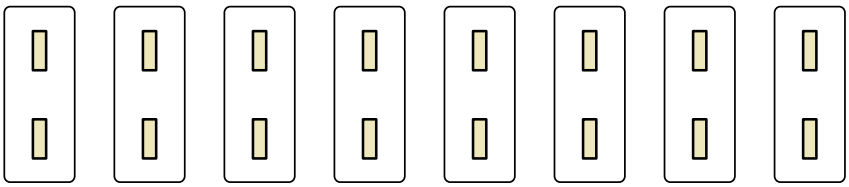

2)

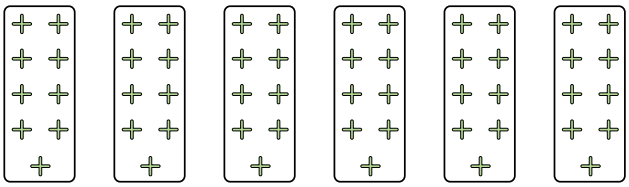

3)

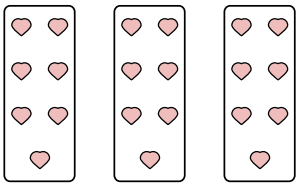

4)

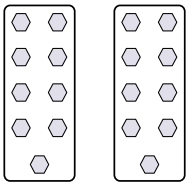

5)

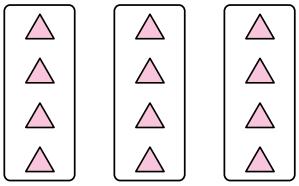

6)

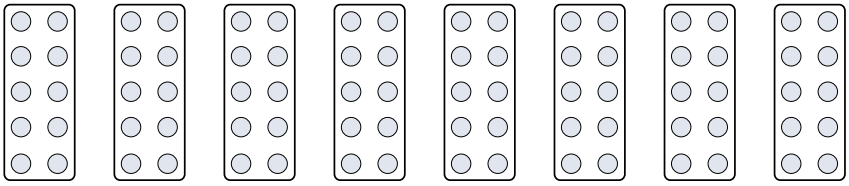

7)

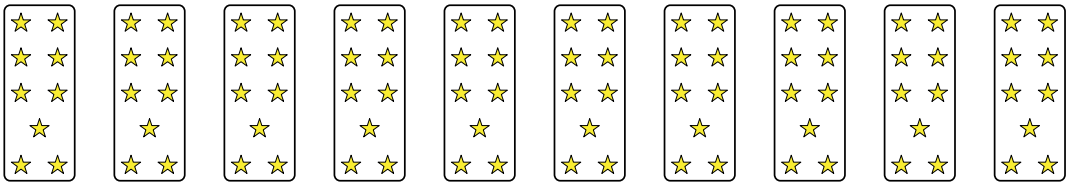

8)

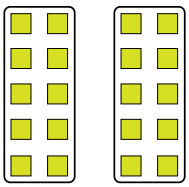

Ответы

об. 9×5=45

1. 8×2=16

2. 6×9=54

3. 3×7=21

4. 2×9=18

5. 3×4=12

6. 8×10=80

7. 10×9=90

8. 2×10=20

1-8	88	75	63	50	38	25	13	0