Написание задач на умножение Имя:

Определите, как нужно изобразить численно данные задачи.

об)

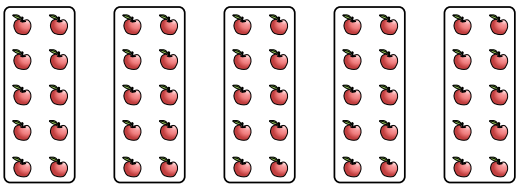

1)

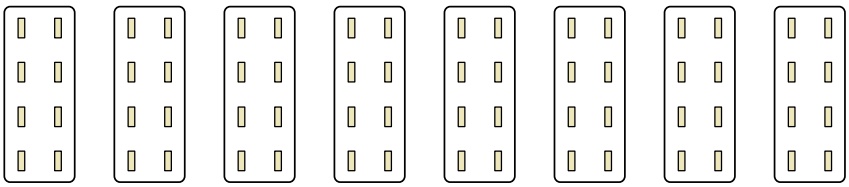

2)

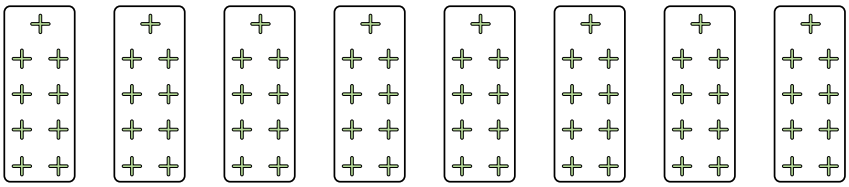

3)

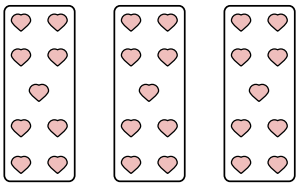

4)

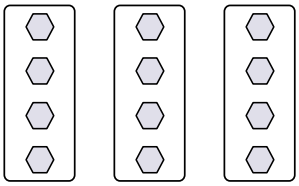

5)

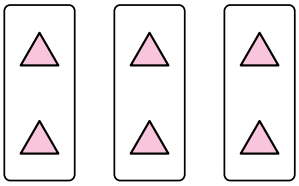

6)

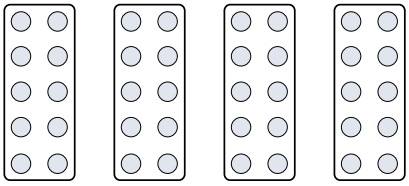

7)

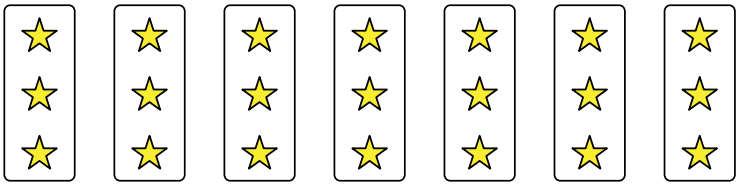

8)

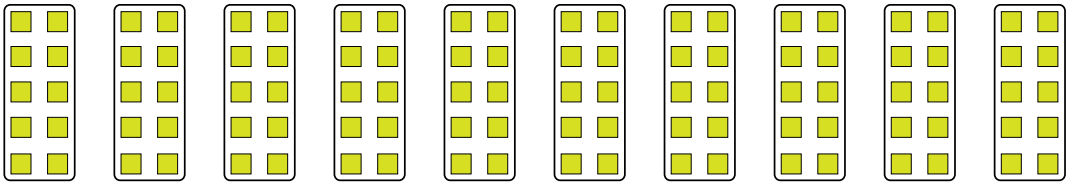

Ответы

об. 5×10=50

1. _____

2. _____

3. _____

4. _____

5. _____

6. _____

7. _____

8. _____

Написание задач на умножение

Имя: **Ключ к правильным ответам**

Определите, как нужно изобразить численно данные задачи.

об)

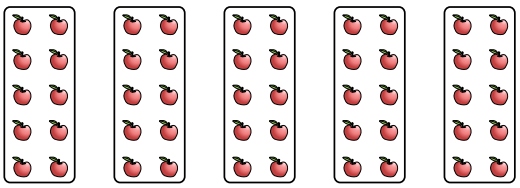

1)

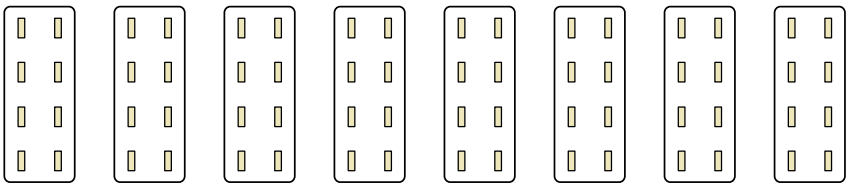

2)

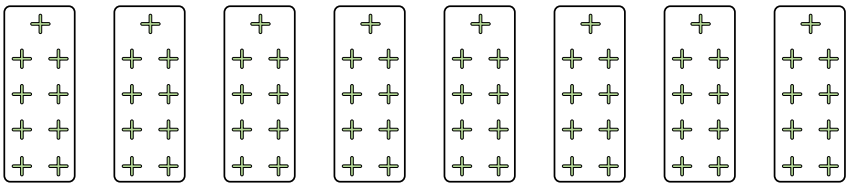

3)

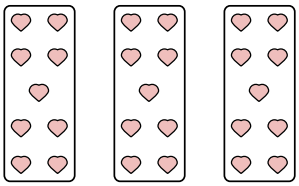

4)

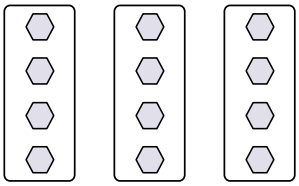

5)

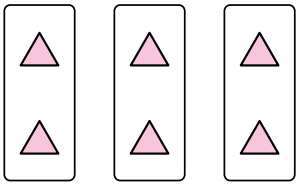

6)

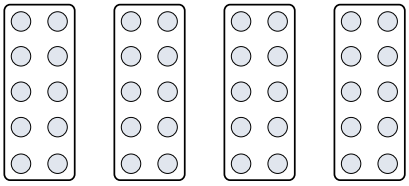

7)

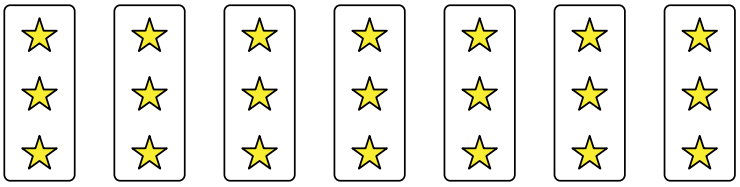

8)

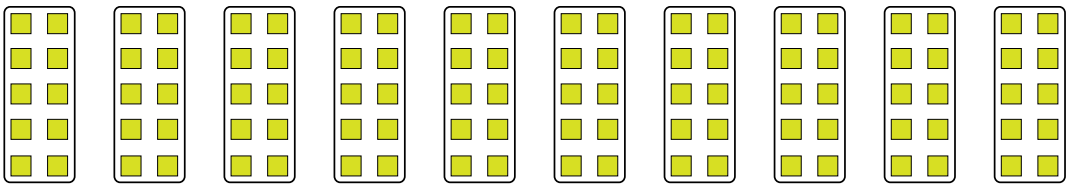

Ответы

об. 5×10=50

1. 8×8=64

2. 8×9=72

3. 3×9=27

4. 3×4=12

5. 3×2=6

6. 4×10=40

7. 7×3=21

8. 10×10=100