Определение симметрии Имя:

Определите, является ли данная линия линией симметрии.

об)

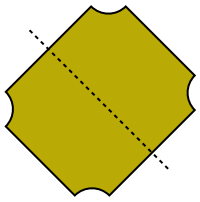

1)

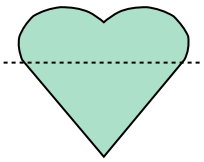

2)

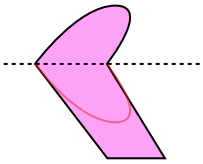

3)

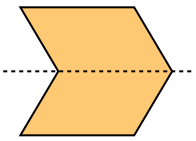

4)

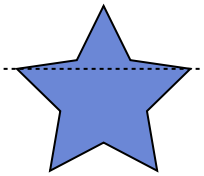

5)

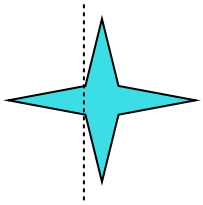

6)

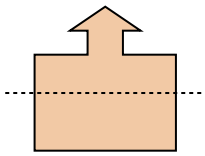

7)

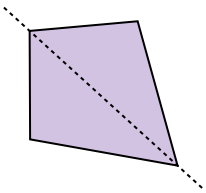

8)

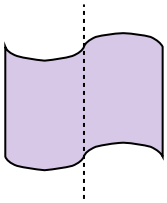

9)

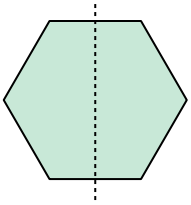

10)

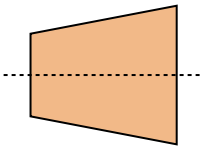

11)

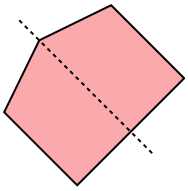

Ответы

об. **да**

1. _____

2. _____

3. _____

4. _____

5. _____

6. _____

7. _____

8. _____

9. _____

10. _____

11. _____

1-10	91	82	73	64	55	45	36	27	18	9
11	0									

Определение симметрии

Имя:

Ключ к правильным ответам

Определите, является ли данная линия линией симметрии.

об)

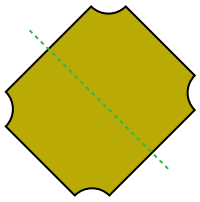

1)

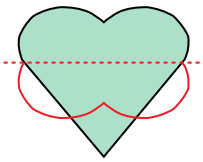

2)

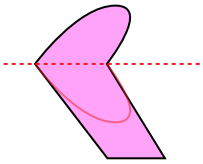

3)

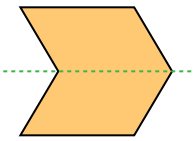

4)

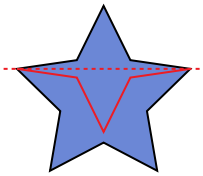

5)

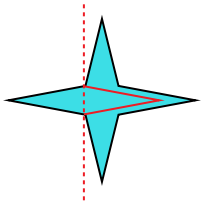

6)

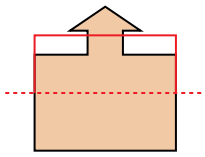

7)

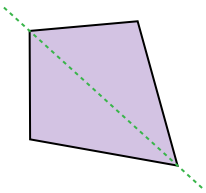

8)

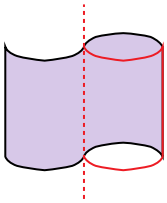

9)

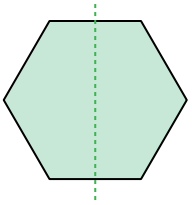

10)

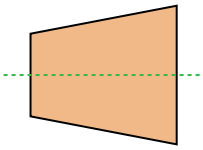

11)

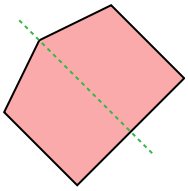

Ответы

об.	да
1.	no
2.	no
3.	да
4.	no
5.	no
6.	no
7.	да
8.	no
9.	да
10.	да
11.	да

1-10	91	82	73	64	55	45	36	27	18	9
11	0									