Заполнение числовой прямой Имя:

Заполните пропуски на числовой прямой. Инкремент каждой прямой равен 1.

1)

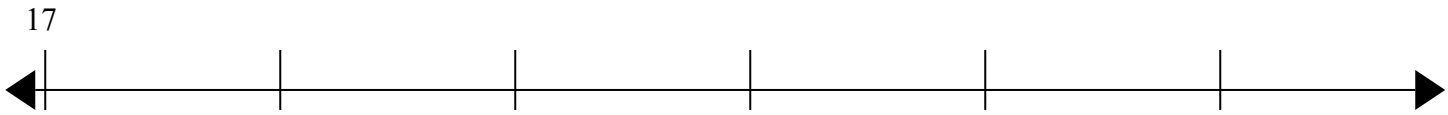

2)

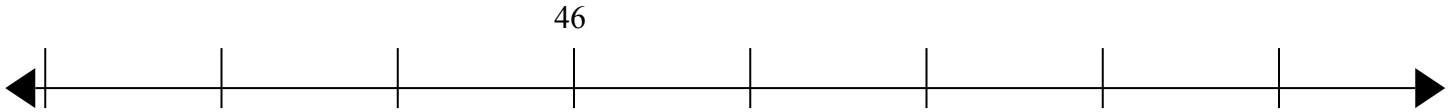

3)

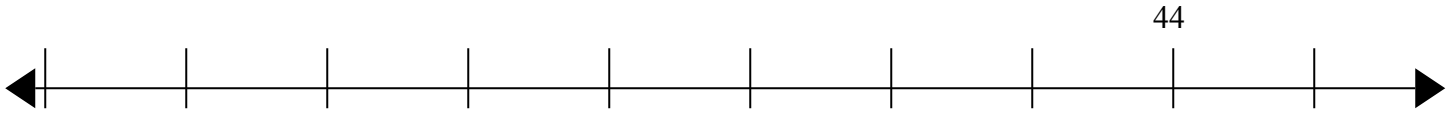

4)

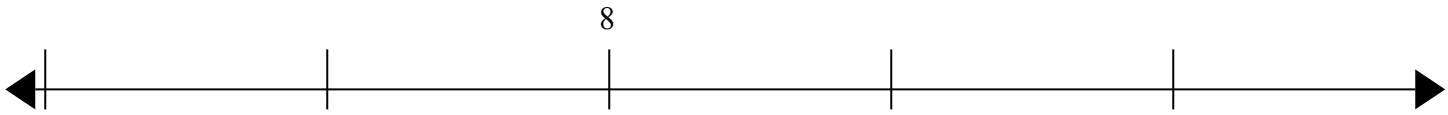

5)

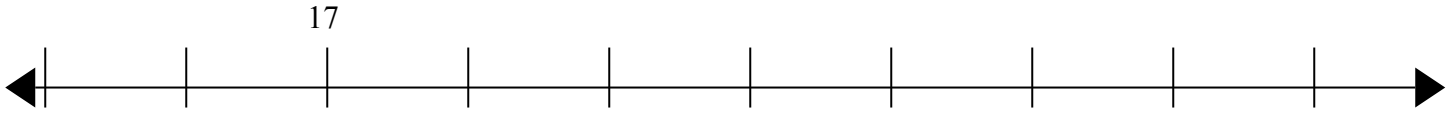

6)

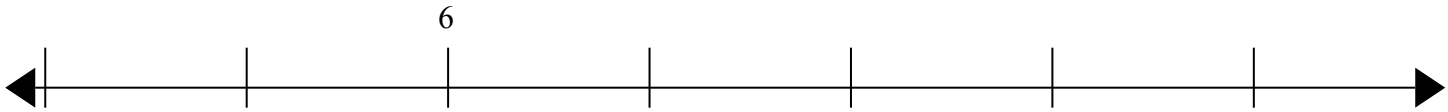

7)

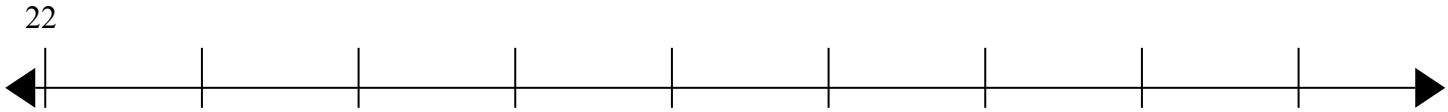

8)

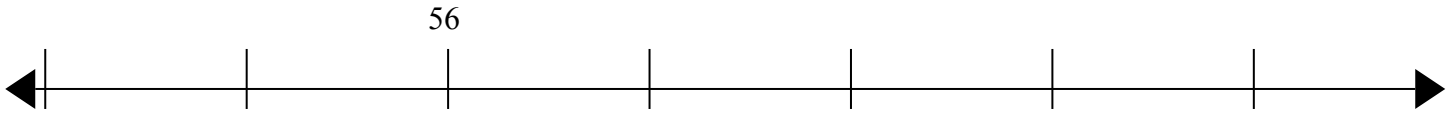

9)

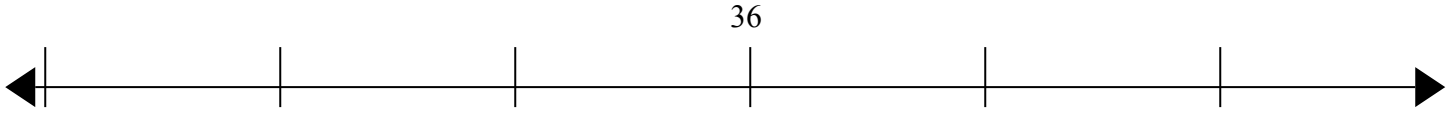

10)

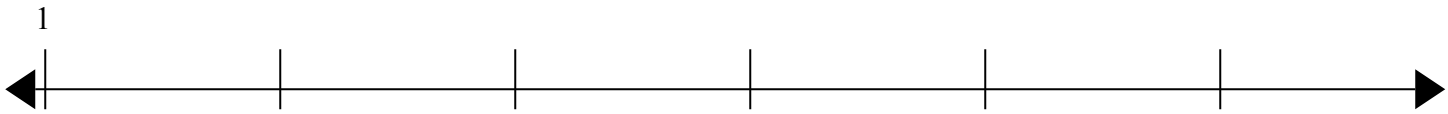

1-10	90	80	70	60	50	40	30	20	10	0

Заполнение числовой прямой Имя: **Ключ к правильным ответам**

Заполните пропуски на числовой прямой. Инкремент каждой прямой равен 1.

1) 17 18 19 20 21 22

2) 43 44 45 46 47 48 49 50

3) 36 37 38 39 40 41 42 43 44 45

4) 6 7 8 9 10

5) 15 16 17 18 19 20 21 22 23 24

6) 4 5 6 7 8 9 10

7) 22 23 24 25 26 27 28 29 30

8) 54 55 56 57 58 59 60

9) 33 34 35 36 37 38

10) 1 2 3 4 5 6

1-10	90	80	70	60	50	40	30	20	10	0