Площадь(по половинчатым блокам) Имя:

Определите площадь закрашенных фигур. Каждый блок равен 1 единице в квадрате (u^2).

1)

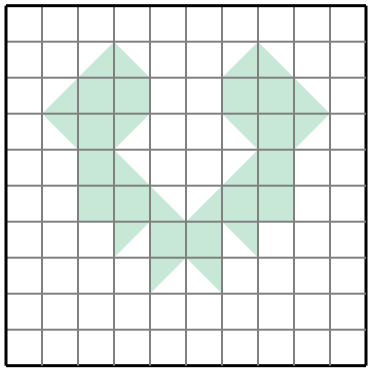

2)

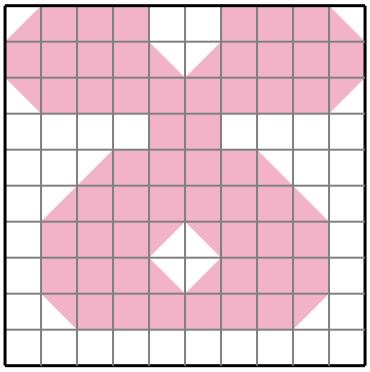

3)

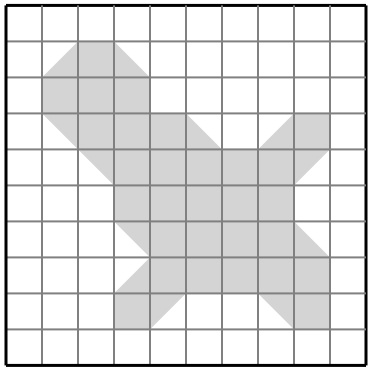

4)

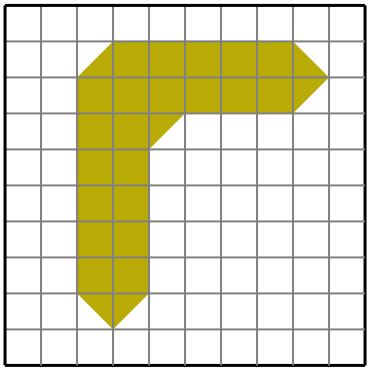

5)

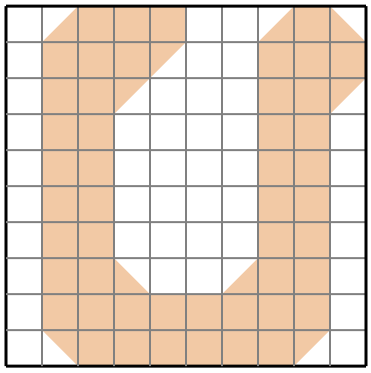

6)

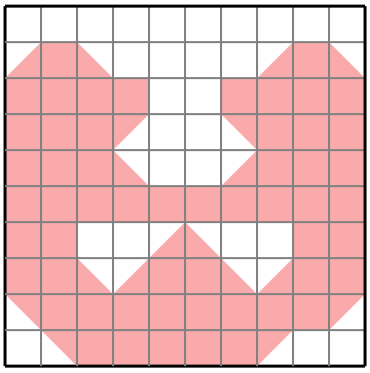

7)

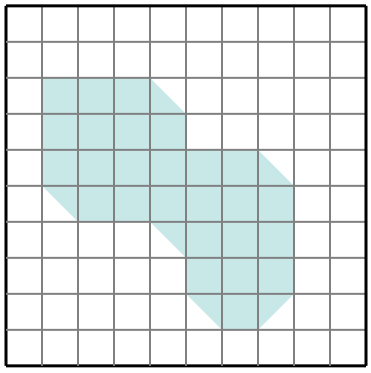

8)

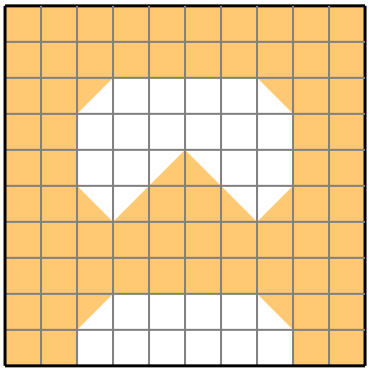

Ответы

1. _____
2. _____
3. _____
4. _____
5. _____
6. _____
7. _____
8. _____

1-8	88	75	63	50	38	25	13	0

Площадь(по половинчатым блокам) Имя: **Ключ к правильным ответам**

Определите площадь закрашенных фигур. Каждый блок равен 1 единице в квадрате (u^2).

1)

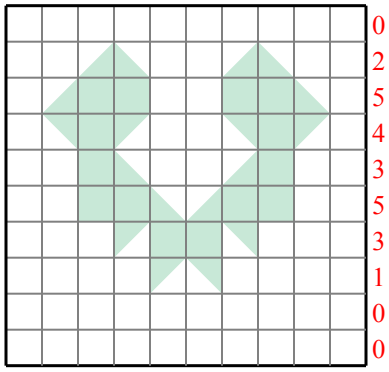

0
2
5
4
3
5
3
1
0
0

2)

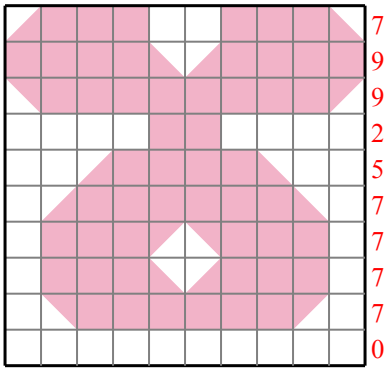

7
9
9
2
5
7
7
7
7
0

3)

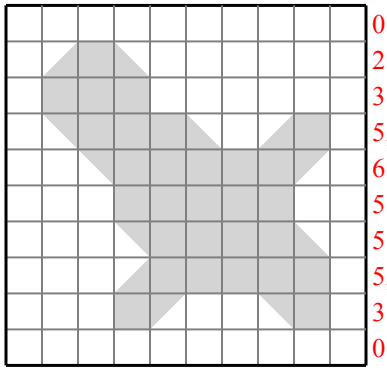

0
2
3
5,5
6
5
5
5,5
3
0

4)

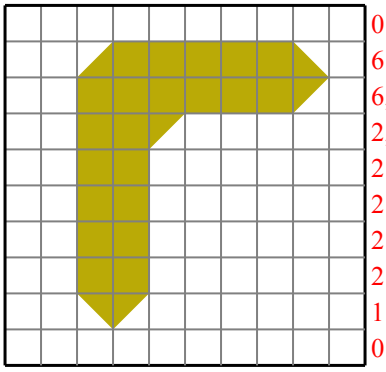

0
6
6,5
2,5
2
2
2
2
1
0

5)

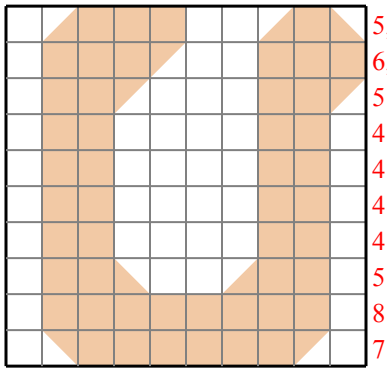

5,5
6,5
5
4
4
4
4
5
8
7

6)

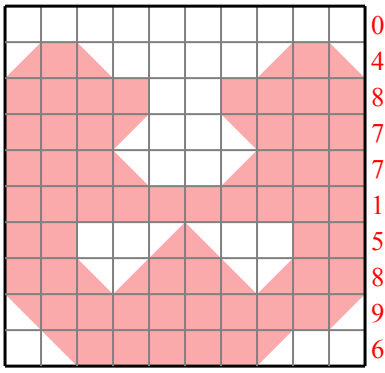

0
4
8
7
7
10
5
8
9
6

7)

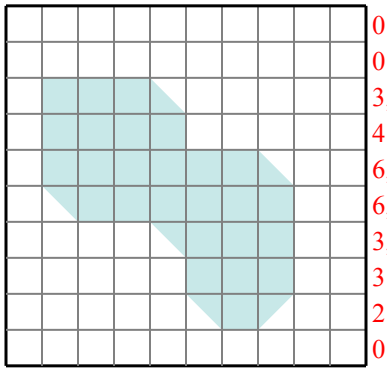

0
0
3,5
4
6,5
6,5
3,5
3
2
0

8)

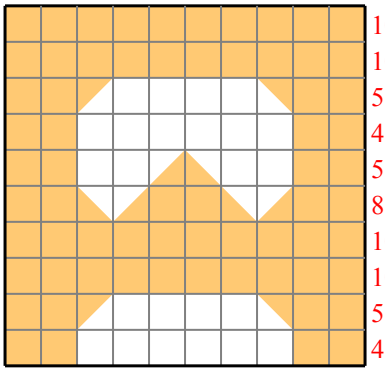

10
10
5
4
5
8
10
10
5
4

Ответы

1. **23 u^2**
2. **60 u^2**
3. **35 u^2**
4. **24 u^2**
5. **53 u^2**
6. **64 u^2**
7. **29 u^2**
8. **71 u^2**

1-8	88	75	63	50	38	25	13	0