Фигуры и пропусками Имя:

Определите число, которое нужно вставить в данную фигуру.

об)

10	
8	2

1)

7	1

2)

5	4

3)

4	
	2

4)

1	8

5)

10	
	8

6)

10	
7	

7)

10	
	1

8)

10	
	9

9)

3	4

10)

1	5

11)

9	
	1

Ответы

об. **10**

1. _____

2. _____

3. _____

4. _____

5. _____

6. _____

7. _____

8. _____

9. _____

10. _____

11. _____

1-10	91	82	73	64	55	45	36	27	18	9
11	0									

Определите число, которое нужно вставить в данную фигуру.

об)

10	
8	2

1)

8	
7	1

2)

9	
5	4

3)

4	
2	2

4)

9	
1	8

5)

10	
2	8

6)

10	
7	3

7)

10	
9	1

8)

10	
1	9

9)

7	
3	4

10)

6	
1	5

11)

9	
8	1

Ответы

об. **10**
1. **8**
2. **9**
3. **2**
4. **9**
5. **2**
6. **3**
7. **9**
8. **1**
9. **7**
10. **6**
11. **8**

1-10	91	82	73	64	55	45	36	27	18	9
11	0									

Фигуры и пропусками Имя:

Определите число, которое нужно вставить в данную фигуру.

об)

10	
8	2

1)

7	1

2)

5	4

3)

4	
	2

4)

1	8

5)

10	
	8

6)

10	
7	

7)

10	
	1

8)

10	
	9

9)

3	4

10)

1	5

11)

9	
	1

Ответы

об. **10**

1. _____

2. _____

3. _____

4. _____

5. _____

6. _____

7. _____

8. _____

9. _____

10. _____

11. _____

1-10	91	82	73	64	55	45	36	27	18	9
11	0									