Определение значения дроби по блокам Имя:

Используйте блок слева для нахождения значения наборов блоков справа.

1)

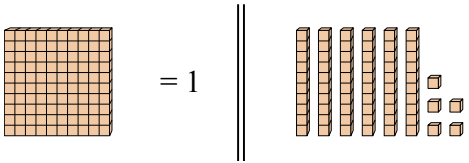

2)

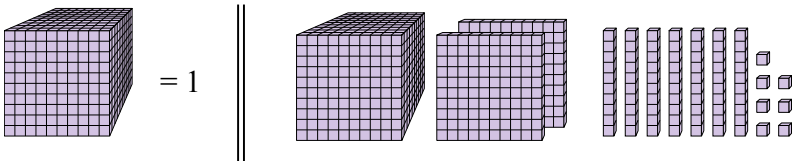

3)

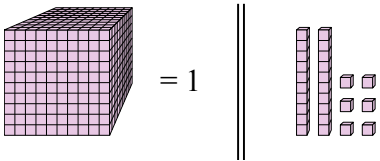

4)

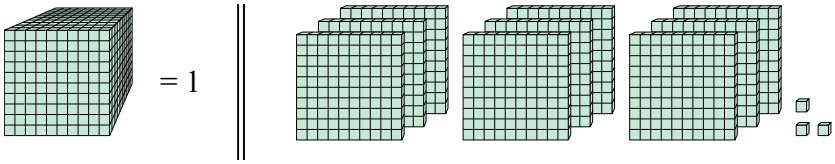

5)

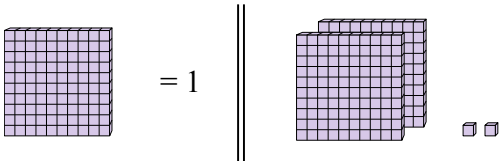

6)

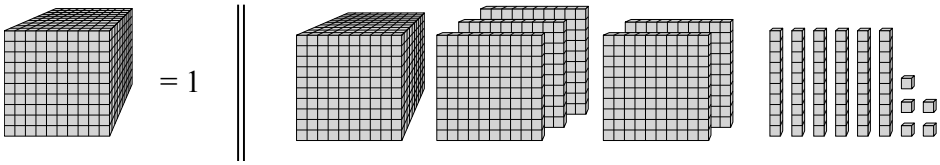

7)

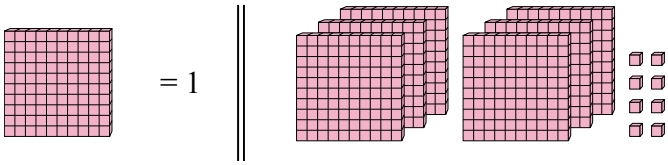

8)

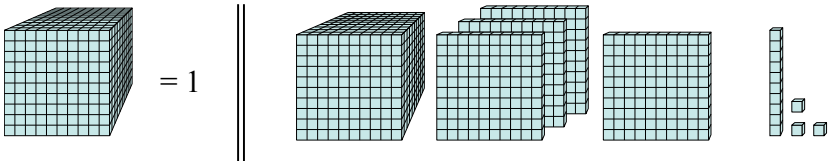

9)

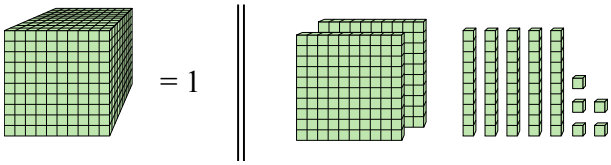

10)

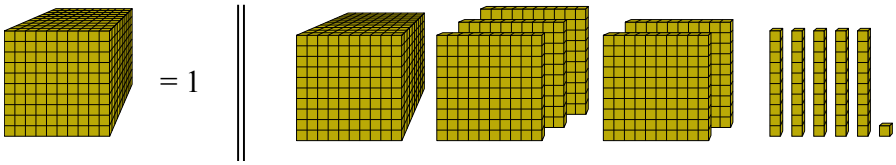

Ответы

1. _____
2. _____
3. _____
4. _____
5. _____
6. _____
7. _____
8. _____
9. _____
10. _____

1-10	90	80	70	60	50	40	30	20	10	0

Определение значения дроби по блокам Имя: **Ключ к правильным ответам**

Используйте блок слева для нахождения значения наборов блоков справа.

1)

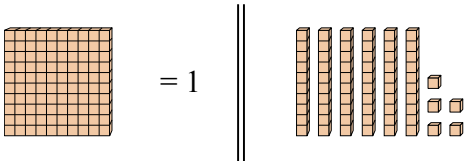

2)

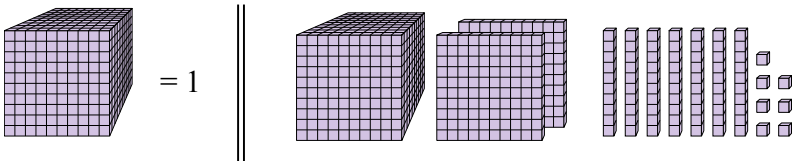

3)

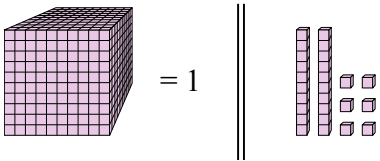

4)

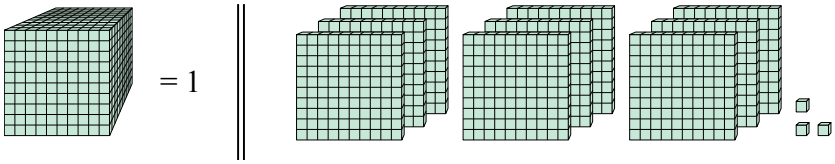

5)

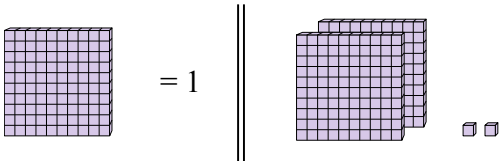

6)

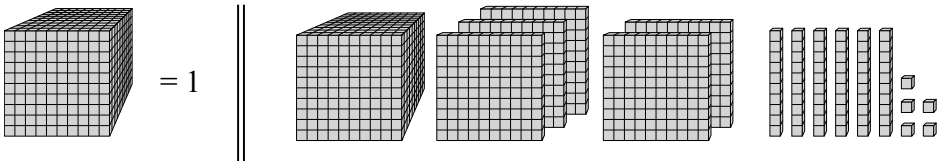

7)

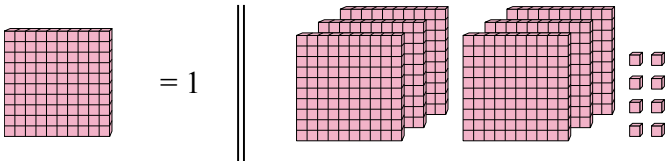

8)

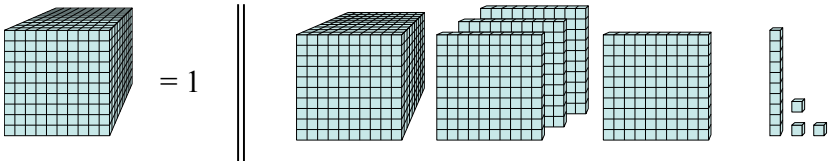

9)

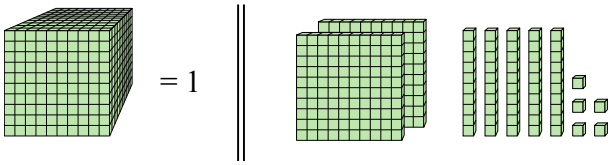

10)

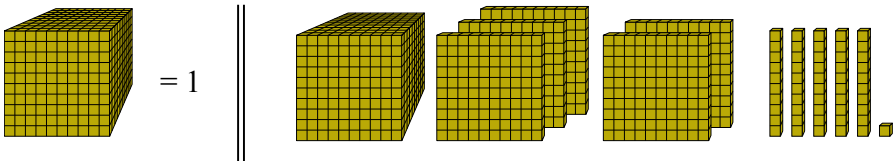

Ответы

1. **0,65**
2. **1,277**
3. **0,026**
4. **0,903**
5. **2,02**
6. **1,565**
7. **6,08**
8. **1,413**
9. **0,255**
10. **1,551**

1-10	90	80	70	60	50	40	30	20	10	0