Нахождение соответствий Имя:

Выразите визуальную проблему в виде уравнения с ответом.

1) 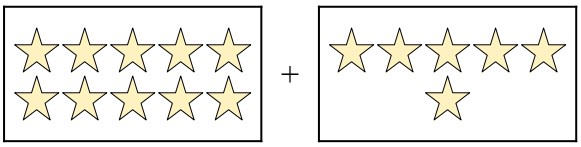

2) 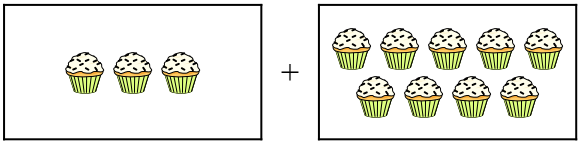

3) 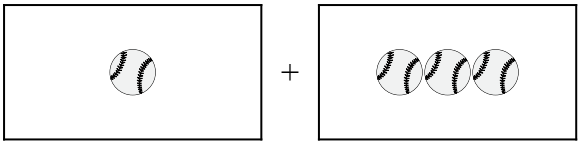

4) 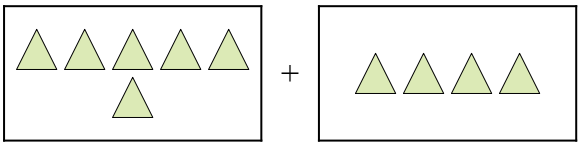

5) 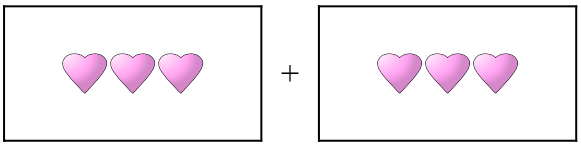

6) 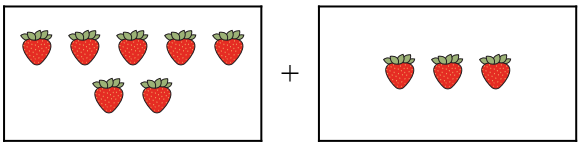

7) 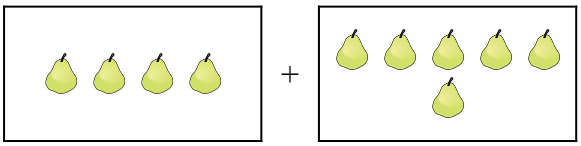

8) 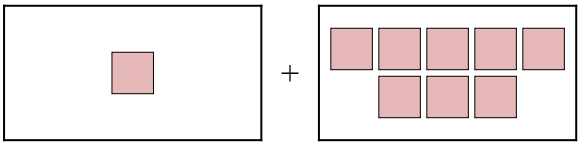

9) 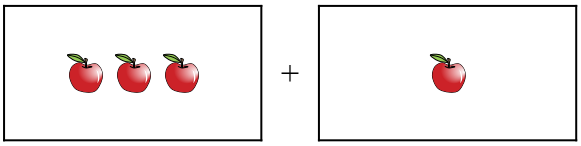

10) 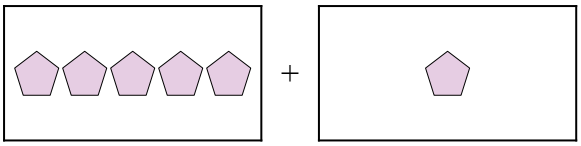

Ответы

1. _____
2. _____
3. _____
4. _____
5. _____
6. _____
7. _____
8. _____
9. _____
10. _____

1-10	90	80	70	60	50	40	30	20	10	0

Нахождение соответствий

Имя: Ключ к правильным ответам

Выразите визуальную проблему в виде уравнения с ответом.

1) 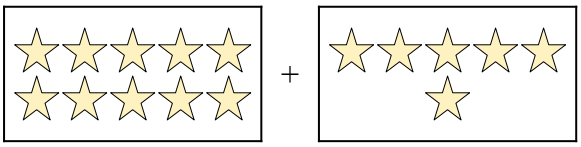

2) 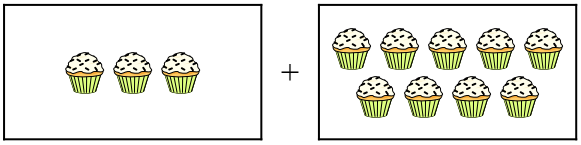

3) 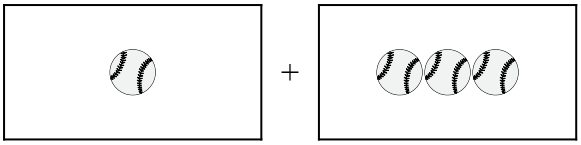

4) 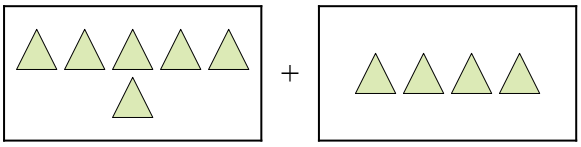

5) 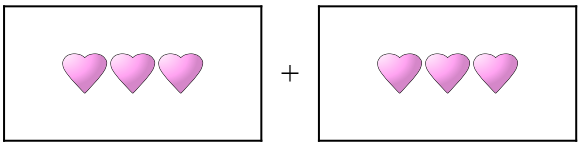

6) 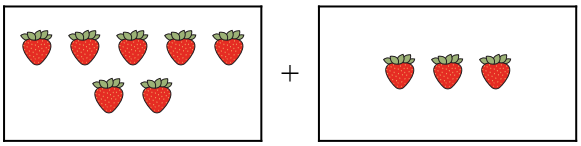

7) 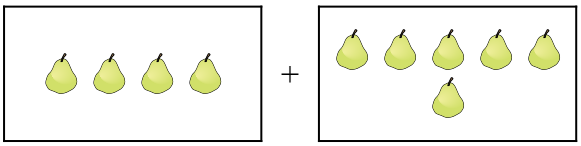

8) 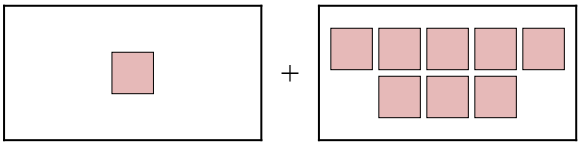

9) 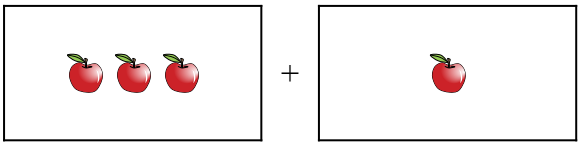

10) 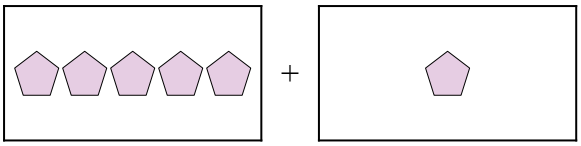

Ответы

1. 10 + 6 = 16
2. 3 + 9 = 12
3. 1 + 3 = 4
4. 6 + 4 = 10
5. 3 + 3 = 6
6. 7 + 3 = 10
7. 4 + 6 = 10
8. 1 + 8 = 9
9. 3 + 1 = 4
10. 5 + 1 = 6

1-10	90	80	70	60	50	40	30	20	10	0