Нахождение соответствий Имя:

Выразите визуальную проблему в виде уравнения с ответом.

1) 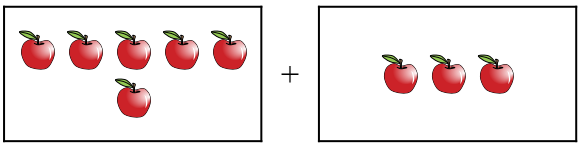

2) 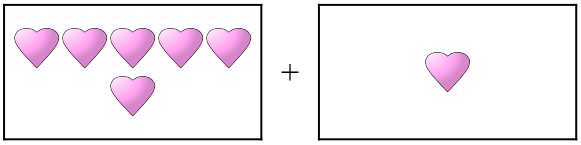

3) 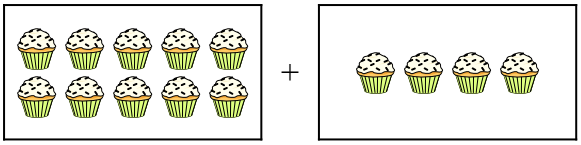

4) 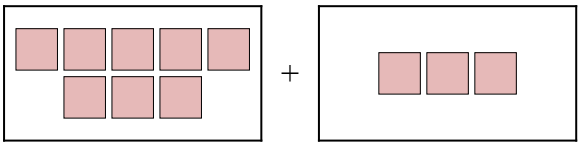

5) 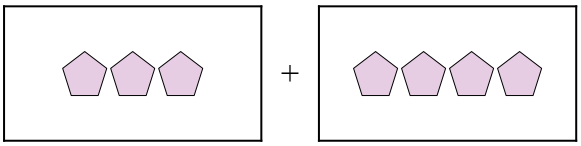

6) 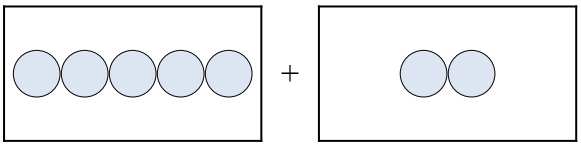

7) 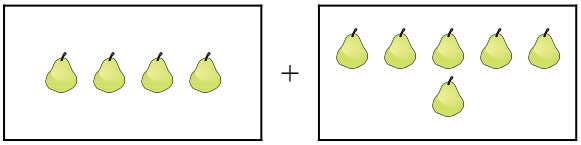

8) 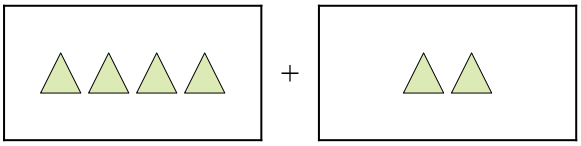

9) 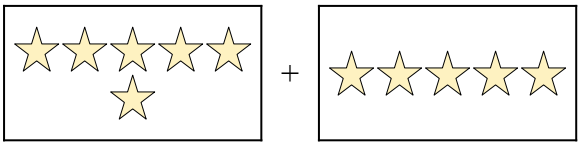

10) 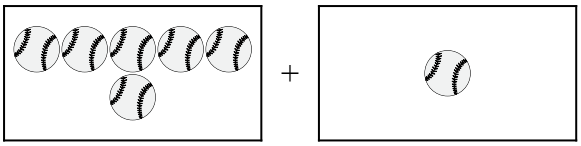

Ответы

1. _____
2. _____
3. _____
4. _____
5. _____
6. _____
7. _____
8. _____
9. _____
10. _____

1-10	90	80	70	60	50	40	30	20	10	0

Нахождение соответствий

Имя: Ключ к правильным ответам

Выразите визуальную проблему в виде уравнения с ответом.

1) 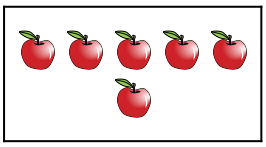 + 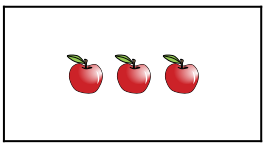

2) 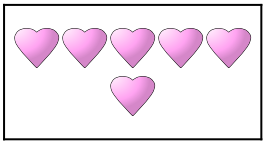 + 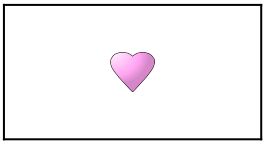

3) 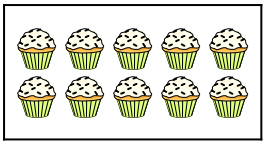 + 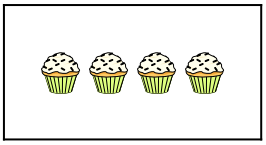

4) 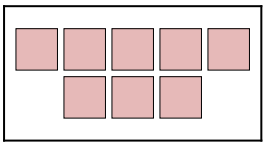 + 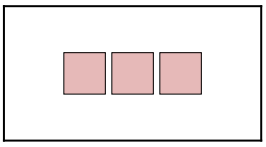

5) 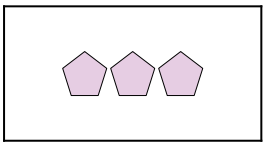 + 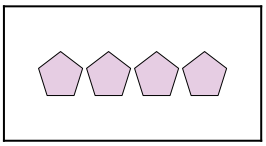

6) 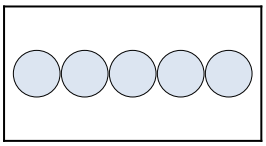 + 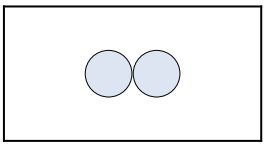

7) 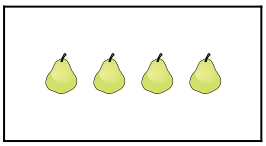 + 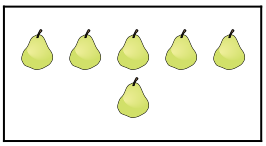

8) 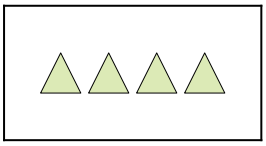 + 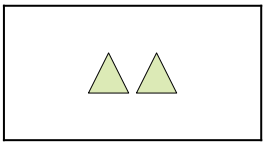

9) 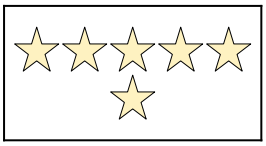 + 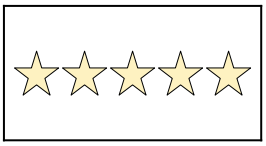

10) 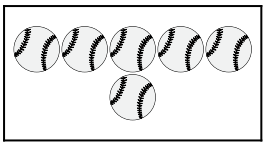 + 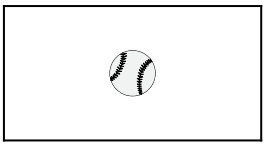

Ответы

1. 6 + 3 = 9
2. 6 + 1 = 7
3. 10 + 4 = 14
4. 8 + 3 = 11
5. 3 + 4 = 7
6. 5 + 2 = 7
7. 4 + 6 = 10
8. 4 + 2 = 6
9. 6 + 5 = 11
10. 6 + 1 = 7

1-10	90	80	70	60	50	40	30	20	10	0