Численное выражение дробей Имя:

Запишите заштрихованную сумму дробью.

об) 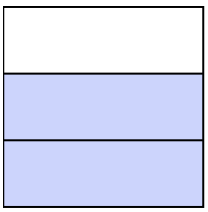

1) 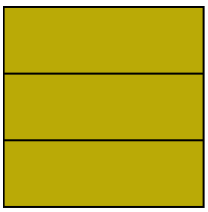

2) 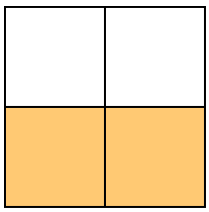

3) 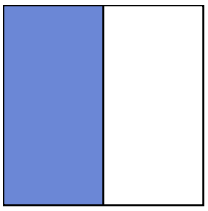

4) 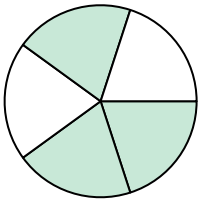

5) 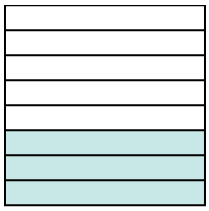

6) 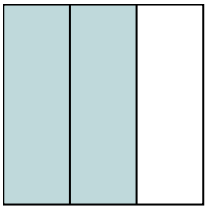

7) 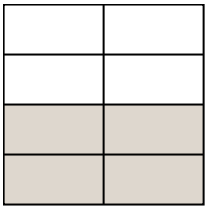

8) 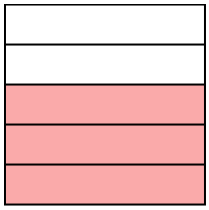

9) 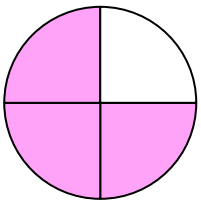

10) 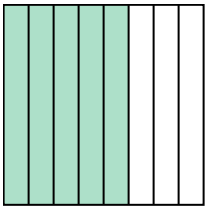

11) 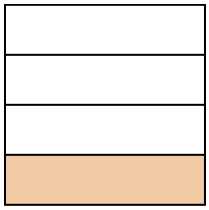

12) 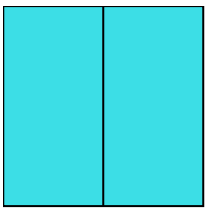

13) 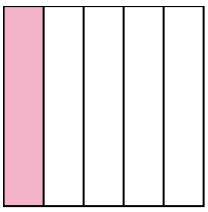

14) 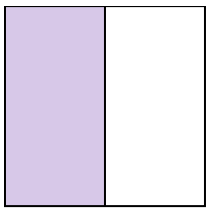

Ответы

об. $\frac{2}{3}$

1. _____
2. _____
3. _____
4. _____
5. _____
6. _____
7. _____
8. _____
9. _____
10. _____
11. _____
12. _____
13. _____
14. _____

1-10	93	86	79	71	64	57	50	43	36	29
11-14	21	14	7	0						

Численное выражение дробей

Имя: **Ключ к правильным ответам**

Запишите заштрихованную сумму дробью.

об)
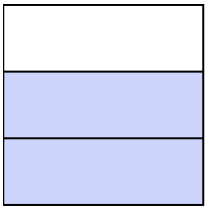

1)
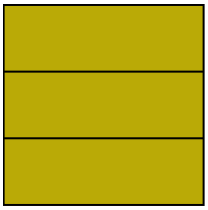

2)
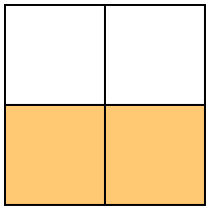

3)
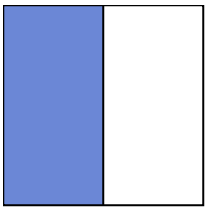

4)
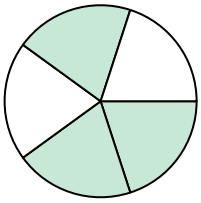

5)
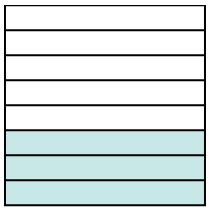

6)
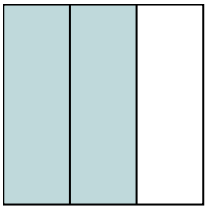

7)
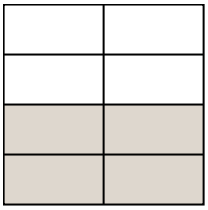

8)
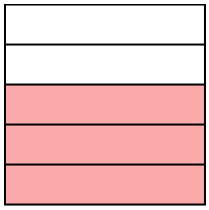

9)
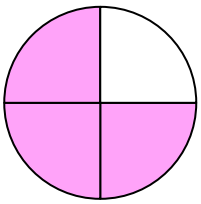

10)
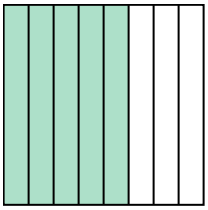

11)
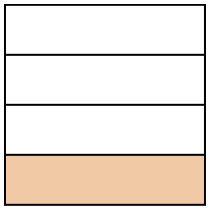

12)
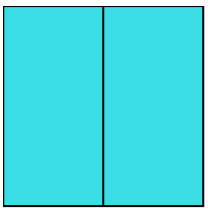

13)
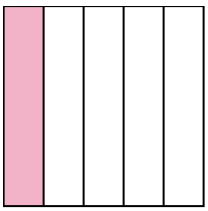

14)
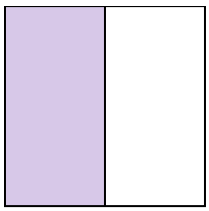

Ответы

об.	$\frac{2}{3}$
1.	$\frac{3}{3}$
2.	$\frac{2}{4}$
3.	$\frac{1}{2}$
4.	$\frac{3}{5}$
5.	$\frac{3}{8}$
6.	$\frac{2}{3}$
7.	$\frac{4}{8}$
8.	$\frac{3}{5}$
9.	$\frac{3}{4}$
10.	$\frac{5}{8}$
11.	$\frac{1}{4}$
12.	$\frac{2}{2}$
13.	$\frac{1}{5}$
14.	$\frac{1}{2}$

1-10	93	86	79	71	64	57	50	43	36	29
11-14	21	14	7	0						