Имя:

Решите каждую задачу.

1) 3:45

A. 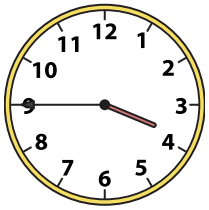

B. 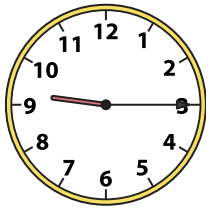

2) 10:15

A. 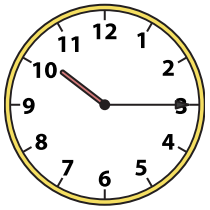

B. 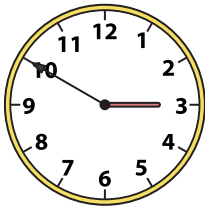

3) 5:45

A. 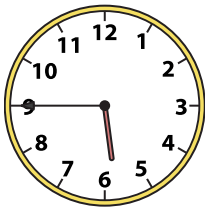

B. 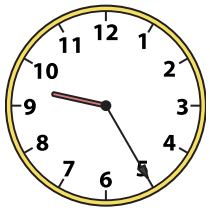

4) 7:00

A. 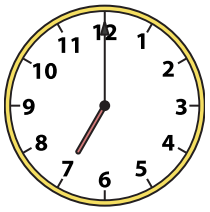

B. 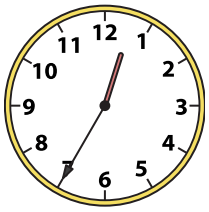

5) 10:00

A. 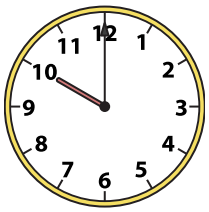

B. 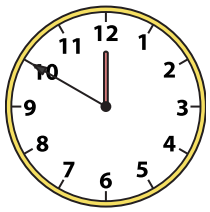

6) 2:15

A. 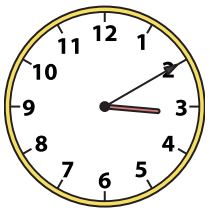

B. 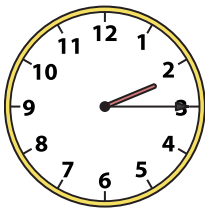

7) 7:30

A. 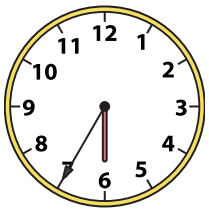

B. 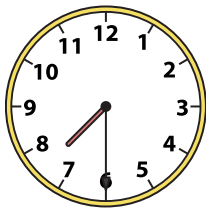

8) 9:15

A. 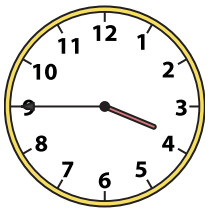

B. 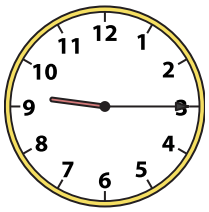

9) 1:15

A. 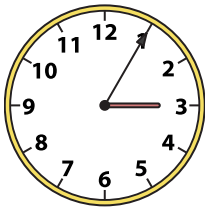

B. 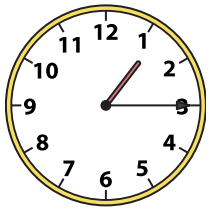

10) 12:30

A. 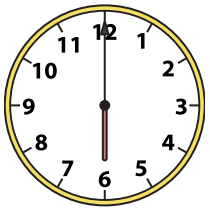

B. 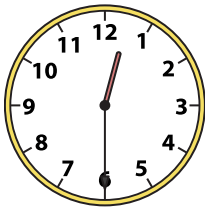

11) 11:45

A. 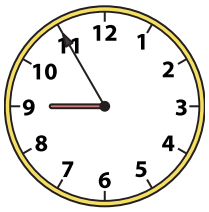

B. 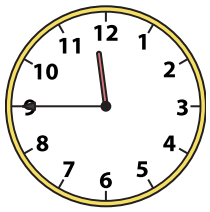

12) 1:15

A. 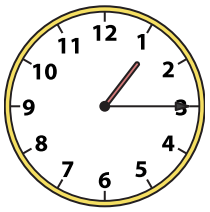

B. 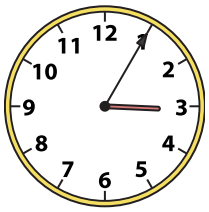

Ответы

1. _____
2. _____
3. _____
4. _____
5. _____
6. _____
7. _____
8. _____
9. _____
10. _____
11. _____
12. _____

1-10	92	83	75	67	58	50	42	33	25	17
11-12	8	0								

Имя: Ключ к правильным ответам

Решите каждую задачу.

1) 3:45

A. 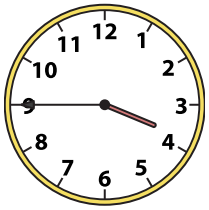

B. 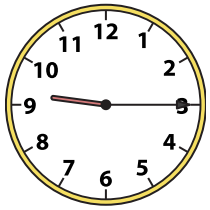

2) 10:15

A. 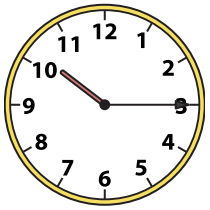

B. 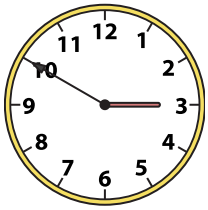

3) 5:45

A. 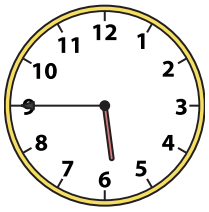

B. 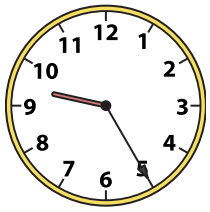

4) 7:00

A. 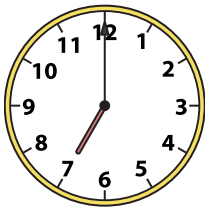

B. 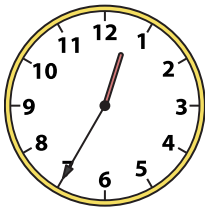

5) 10:00

A. 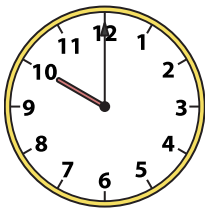

B. 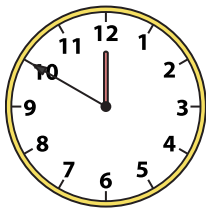

6) 2:15

A. 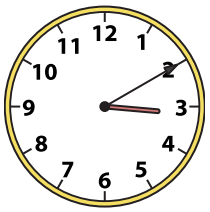

B. 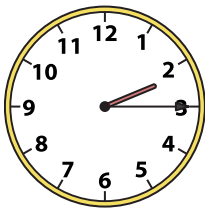

7) 7:30

A. 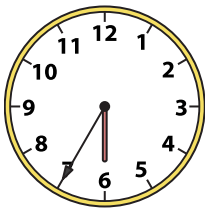

B. 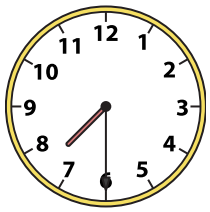

8) 9:15

A. 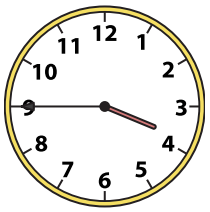

B. 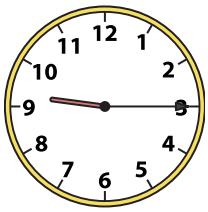

9) 1:15

A. 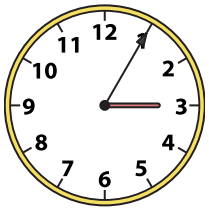

B. 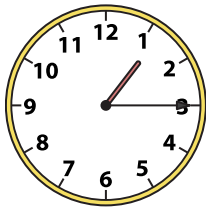

10) 12:30

A. 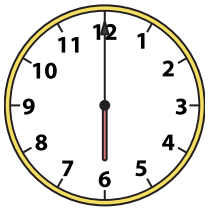

B. 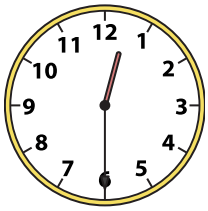

11) 11:45

A. 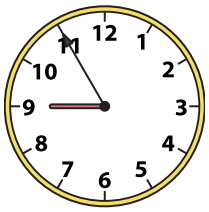

B. 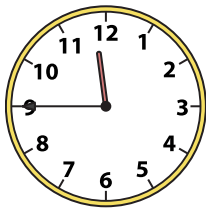

12) 1:15

A. 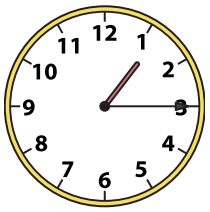

B. 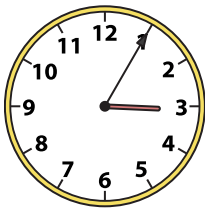

Ответы

1. A
2. A
3. A
4. A
5. A
6. B
7. B
8. B
9. B
10. B
11. B
12. A

1-10	92	83	75	67	58	50	42	33	25	17
11-12	8	0								