Деление по числовой прямой Имя:

Используйте числовую прямую для решения задачи. Первая отмечена для Вас.

1)

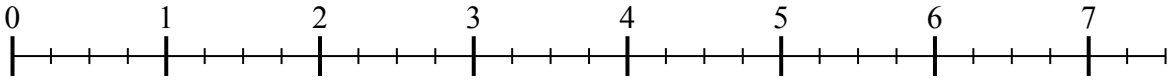

$7 : \frac{1}{4}$

2)

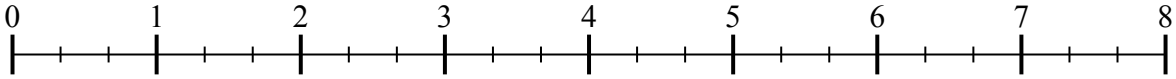

$7 : \frac{1}{3}$

3)

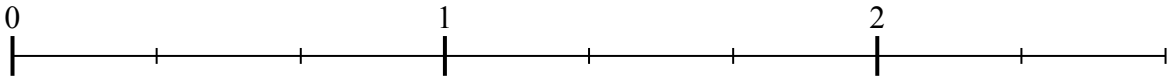

$2 : \frac{1}{3}$

4)

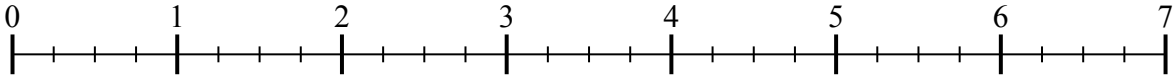

$6 : \frac{1}{4}$

5)

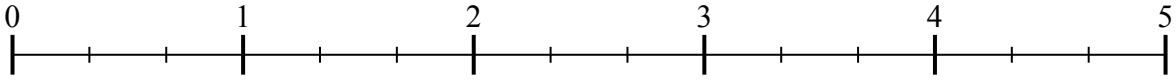

$4 : \frac{1}{3}$

6)

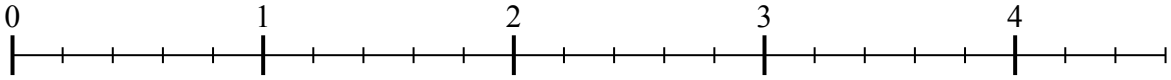

$4 : \frac{1}{5}$

7)

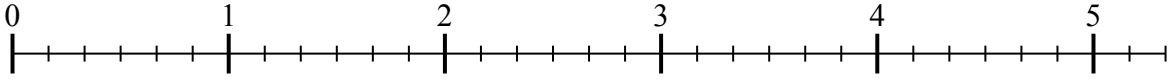

$5 : \frac{1}{6}$

8)

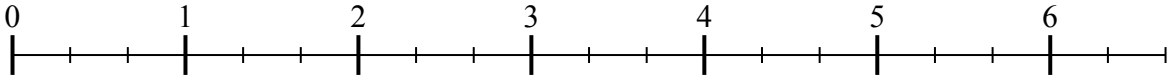

$6 : \frac{1}{3}$

9)

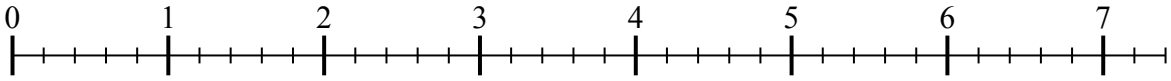

$7 : \frac{1}{5}$

Ответы

1. _____
2. _____
3. _____
4. _____
5. _____
6. _____
7. _____
8. _____
9. _____

1-9	89	78	67	56	44	33	22	11	0

Используйте числовую прямую для решения задачи. Первая отмечена для Вас.

1)

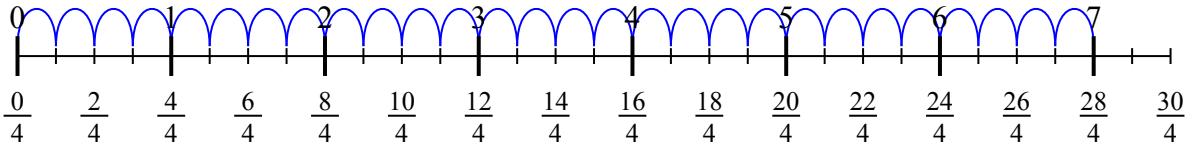

$7 : \frac{1}{4}$

2)

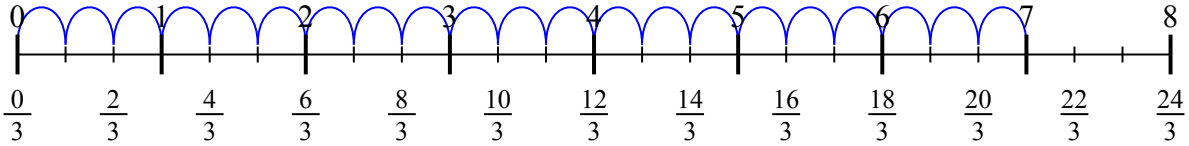

$7 : \frac{1}{3}$

3)

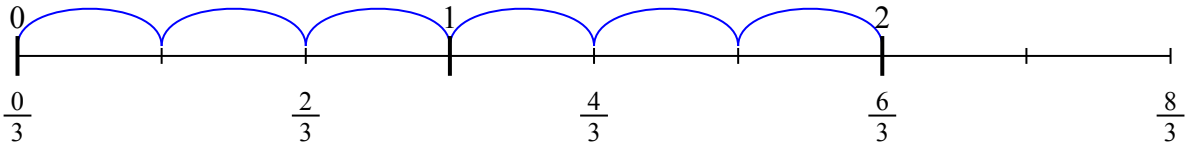

$2 : \frac{1}{3}$

4)

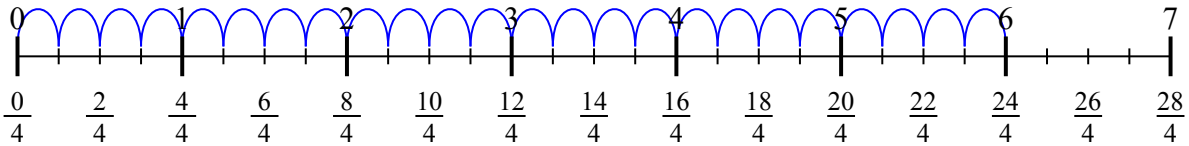

$6 : \frac{1}{4}$

5)

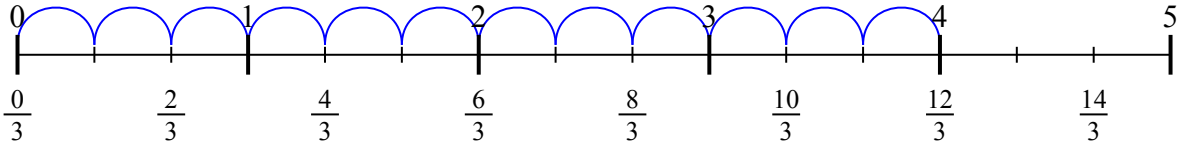

$4 : \frac{1}{3}$

6)

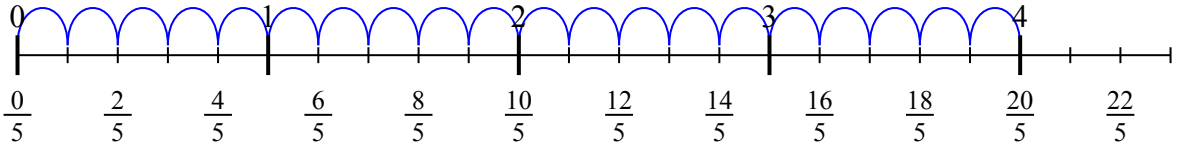

$4 : \frac{1}{5}$

7)

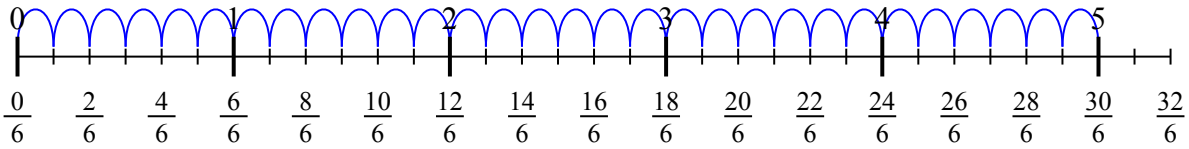

$5 : \frac{1}{6}$

8)

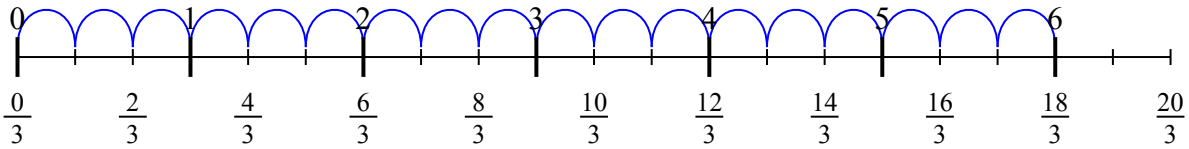

$6 : \frac{1}{3}$

9)

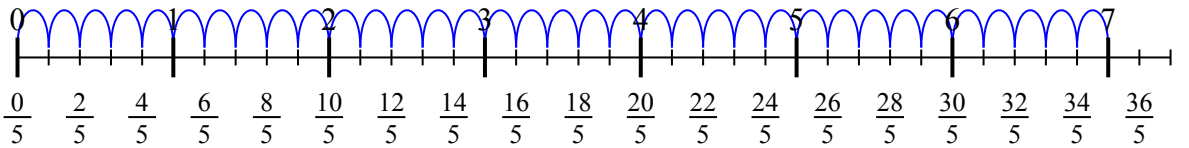

$7 : \frac{1}{5}$

Ответы

1. $\frac{28}{1}$
2. $\frac{21}{1}$
3. $\frac{6}{1}$
4. $\frac{24}{1}$
5. $\frac{12}{1}$
6. $\frac{20}{1}$
7. $\frac{30}{1}$
8. $\frac{18}{1}$
9. $\frac{35}{1}$

1-9	89	78	67	56	44	33	22	11	0

Деление по числовой прямой Имя:

Используйте числовую прямую для решения задачи. Первая отмечена для Вас.

$^{20}/_{1}$	$^{35}/_{1}$	$^{12}/_{1}$	$^{28}/_{1}$
$^{21}/_{1}$	$^{6}/_{1}$	$^{18}/_{1}$	$^{24}/_{1}$
$^{30}/_{1}$			

1)

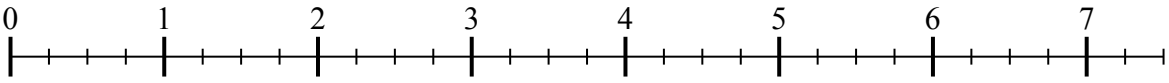

$7 : {}^{1}/_{4}$

2)

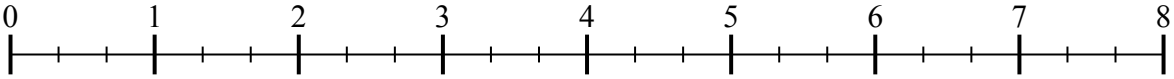

$7 : {}^{1}/_{3}$

3)

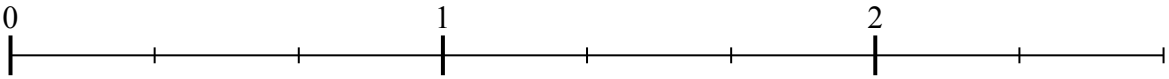

$2 : {}^{1}/_{3}$

4)

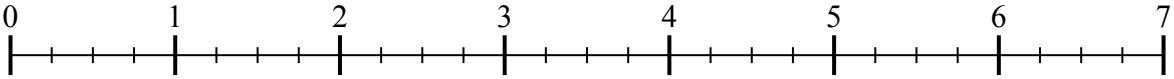

$6 : {}^{1}/_{4}$

5)

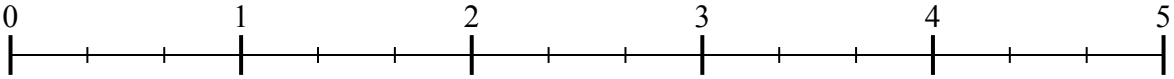

$4 : {}^{1}/_{3}$

6)

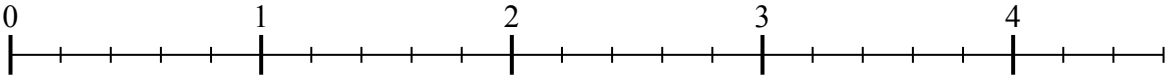

$4 : {}^{1}/_{5}$

7)

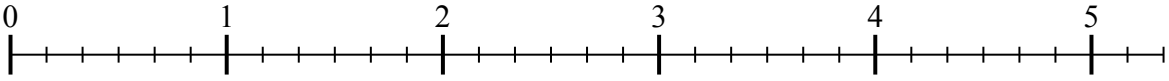

$5 : {}^{1}/_{6}$

8)

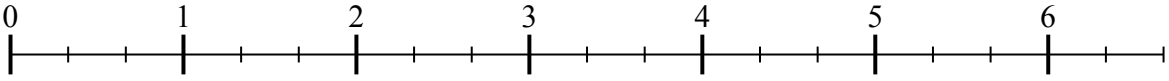

$6 : {}^{1}/_{3}$

9)

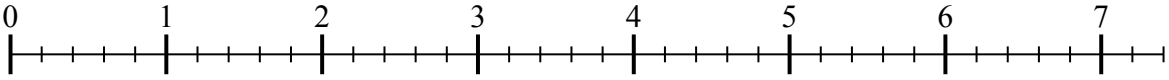

$7 : {}^{1}/_{5}$

Ответы

1. _____
2. _____
3. _____
4. _____
5. _____
6. _____
7. _____
8. _____
9. _____

1-9	89	78	67	56	44	33	22	11	0