Написание дробей

Имя:

Напишите дробь, равную закрашенной части в фигуре.

1) 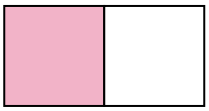

2) 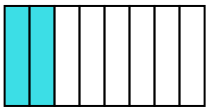

3) 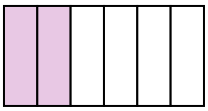

4) 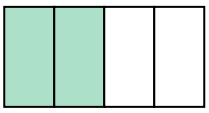

5) 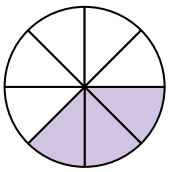

6) 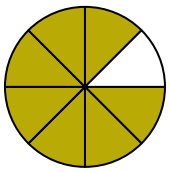

7) 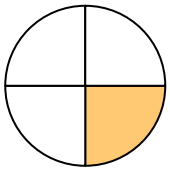

8) 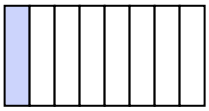

9) 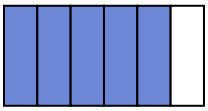

10) 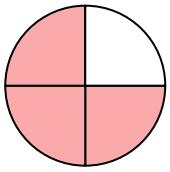

11) 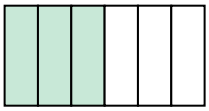

12) 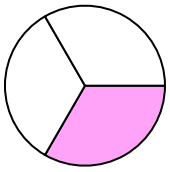

13) 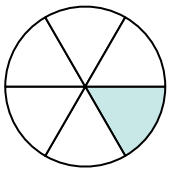

14) 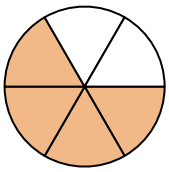

15) 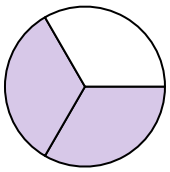

16) 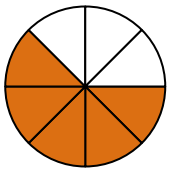

17) 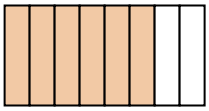

18) 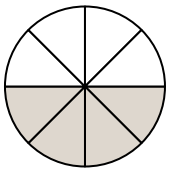

Ответы

1. _____
2. _____
3. _____
4. _____
5. _____
6. _____
7. _____
8. _____
9. _____
10. _____
11. _____
12. _____
13. _____
14. _____
15. _____
16. _____
17. _____
18. _____

1-10	94	89	83	78	72	67	61	56	50	44
11-18	39	33	28	22	17	11	6	0		

Написание дробей

Имя: **Ключ к правильным ответам**

Напишите дробь, равную закрашенной части в фигуре.

1) 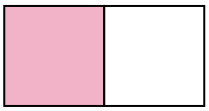

2) 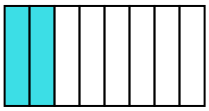

3) 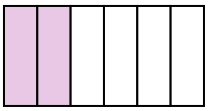

4) 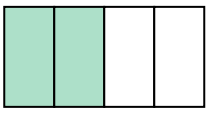

5) 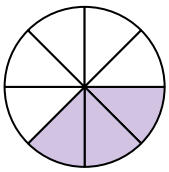

6) 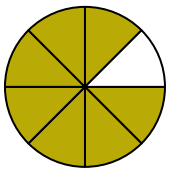

7) 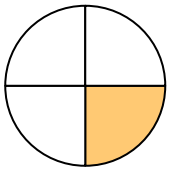

8) 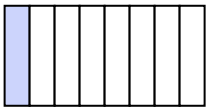

9) 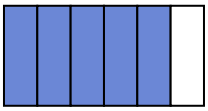

10) 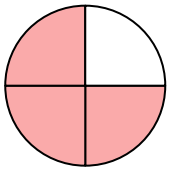

11) 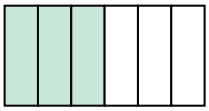

12) 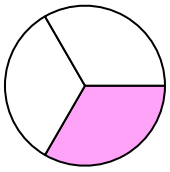

13) 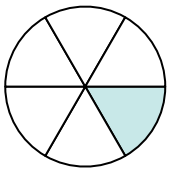

14) 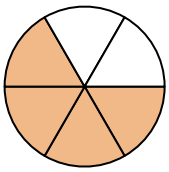

15) 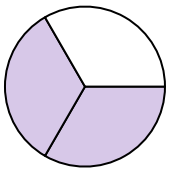

16) 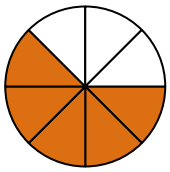

17) 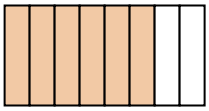

18) 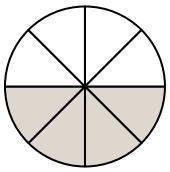

Ответы

1. $\frac{1}{2}$
2. $\frac{2}{8}$
3. $\frac{2}{6}$
4. $\frac{2}{4}$
5. $\frac{3}{8}$
6. $\frac{7}{8}$
7. $\frac{1}{4}$
8. $\frac{1}{8}$
9. $\frac{5}{6}$
10. $\frac{3}{4}$
11. $\frac{3}{6}$
12. $\frac{1}{3}$
13. $\frac{1}{6}$
14. $\frac{4}{6}$
15. $\frac{2}{3}$
16. $\frac{5}{8}$
17. $\frac{6}{8}$
18. $\frac{4}{8}$

1-10	94	89	83	78	72	67	61	56	50	44
11-18	39	33	28	22	17	11	6	0		