Написание задач на умножение Имя:

Определите, как нужно изобразить численно данные задачи.

об)

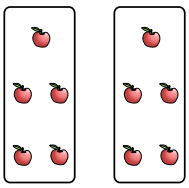

1)

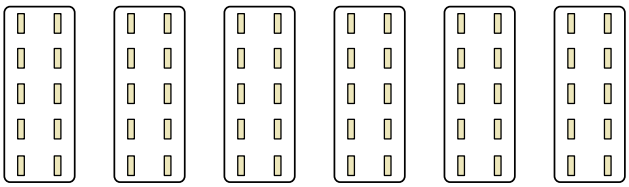

2)

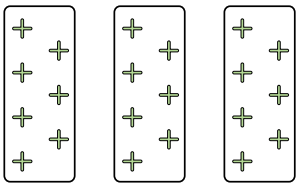

3)

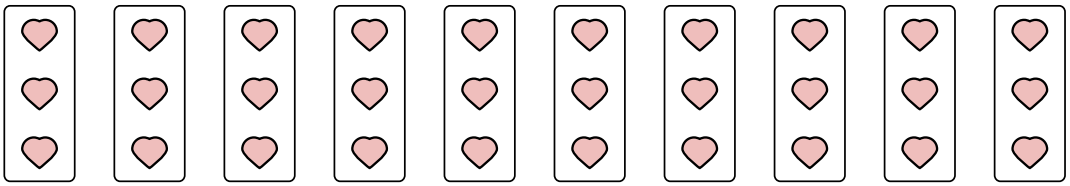

4)

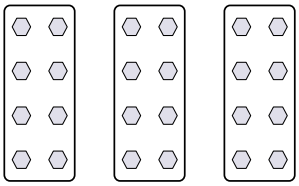

5)

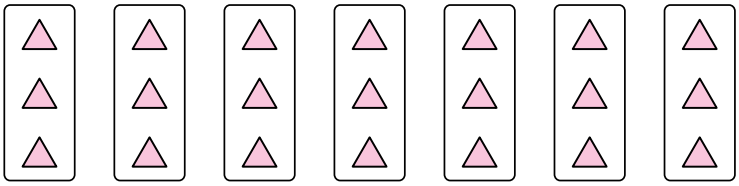

6)

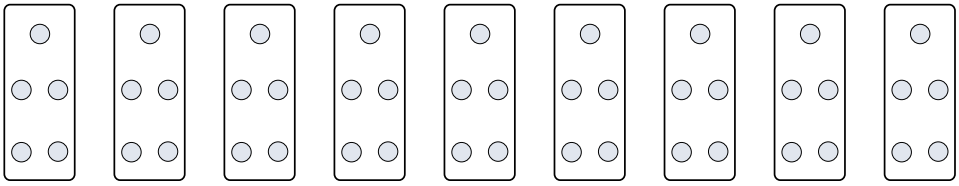

7)

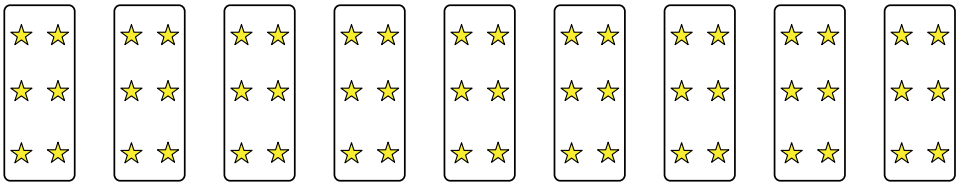

8)

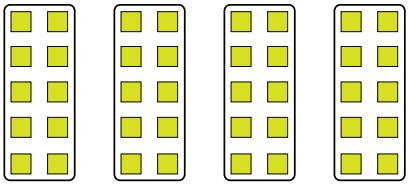

Ответы

об. 2×5=10

1. _____

2. _____

3. _____

4. _____

5. _____

6. _____

7. _____

8. _____

1-8	88	75	63	50	38	25	13	0

Написание задач на умножение

Имя: **Ключ к правильным ответам**

Определите, как нужно изобразить численно данные задачи.

об)

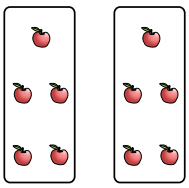

1)

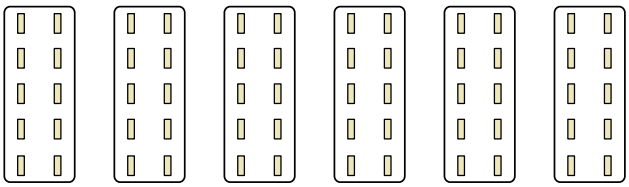

2)

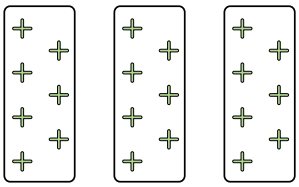

3)

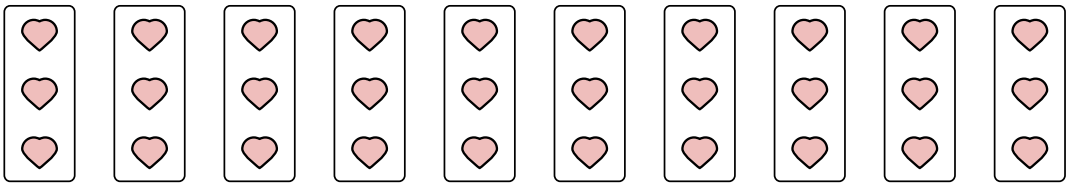

4)

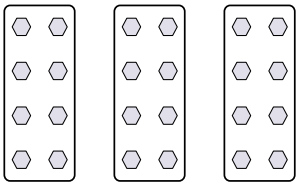

5)

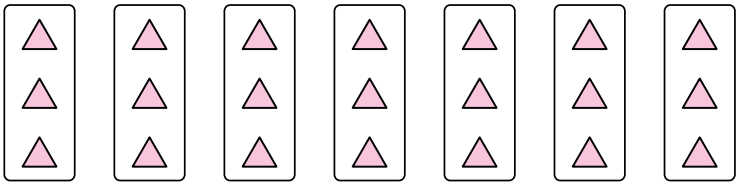

6)

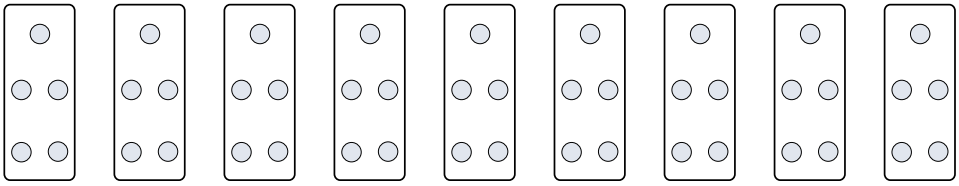

7)

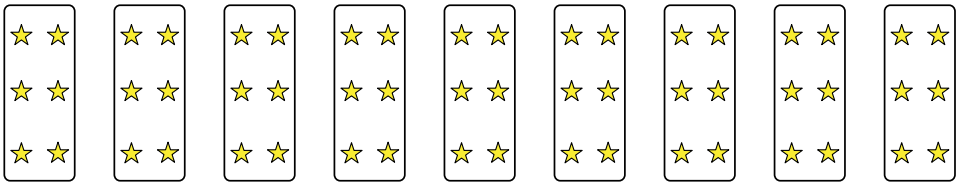

8)

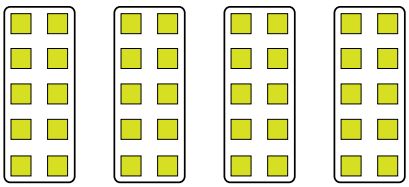

Ответы

об.	2×5=10
1.	6×10=60
2.	3×7=21
3.	10×3=30
4.	3×8=24
5.	7×3=21
6.	9×5=45
7.	9×6=54
8.	4×10=40

1-8	88	75	63	50	38	25	13	0