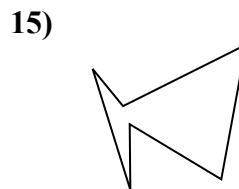
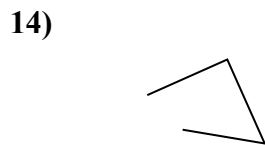

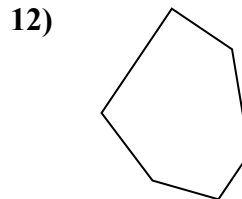
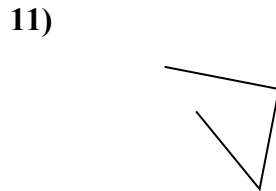
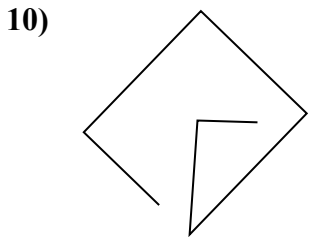
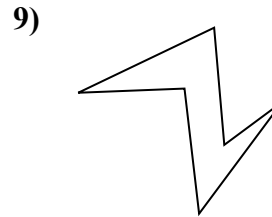
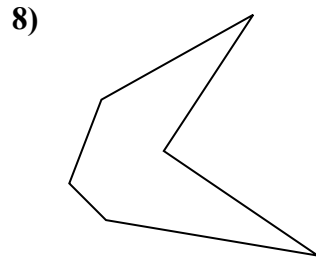
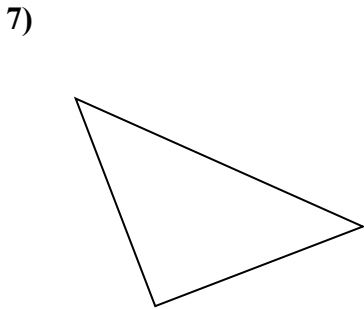
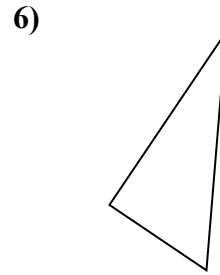
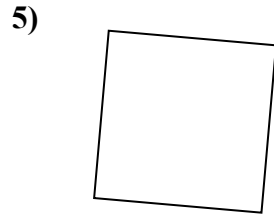

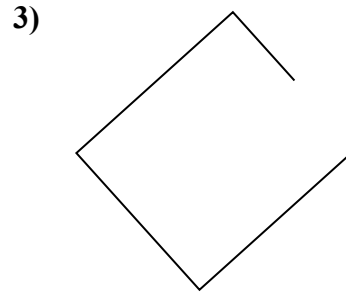
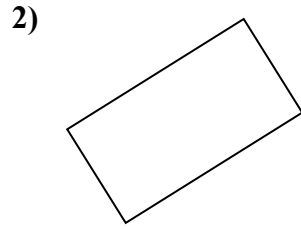
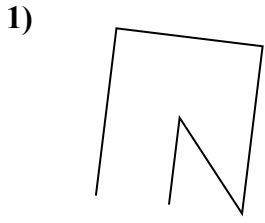




Определите, какая фигура изображена перед нами.

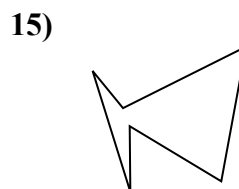
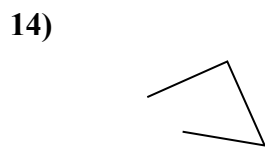

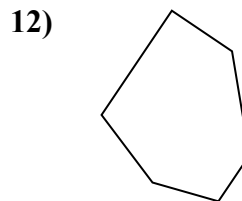
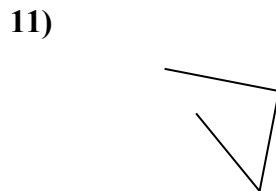
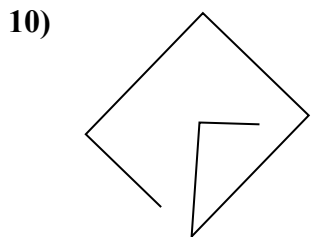
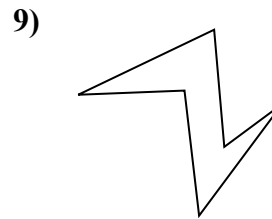
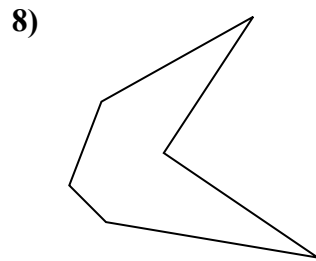
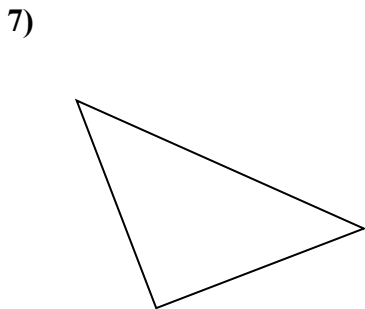
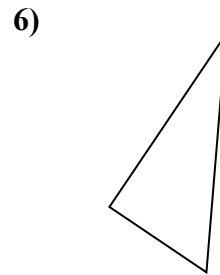
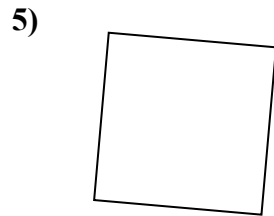

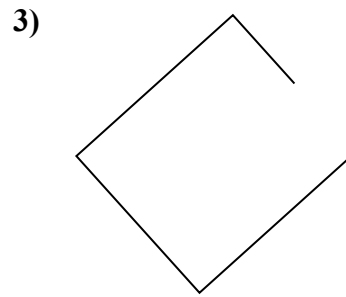
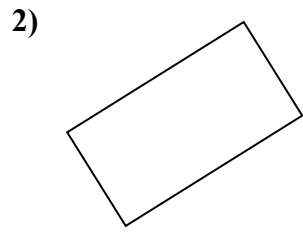
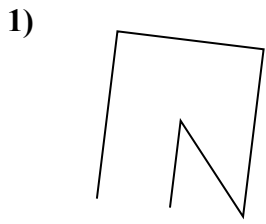
ОТВЕТЫ



- 1. _____
- 2. _____
- 3. _____
- 4. _____
- 5. _____
- 6. _____
- 7. _____
- 8. _____
- 9. _____
- 10. _____
- 11. _____
- 12. _____
- 13. _____
- 14. _____
- 15. _____



Определите, какая фигура изображена перед нами.



ОТВЕТЫ

1. другая

2. прямоугольник

3. другая

4. прямоугольник

5. квадрат

6. треугольник

7. треугольник

8. шестиугольник

9. шестиугольник

10. другая

11. другая

12. шестиугольник

13. прямоугольник

14. другая

15. шестиугольник