Определение фигур Имя:

Определите, какая фигура изображена перед нами.

1)

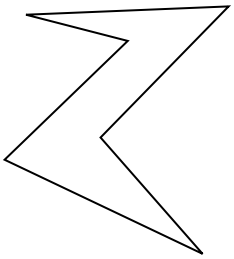

2)

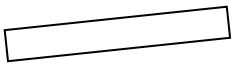

3)

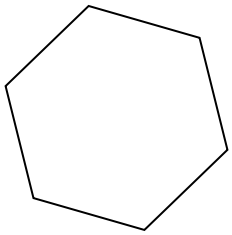

4)

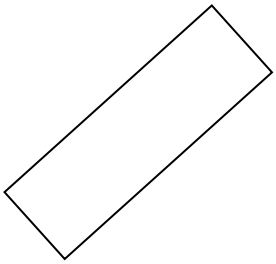

5)

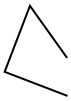

6)

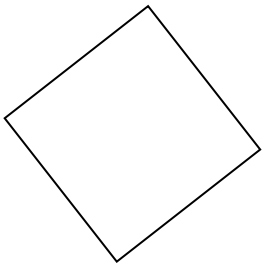

7)

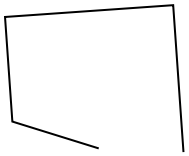

8)

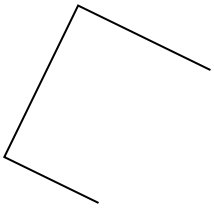

9)

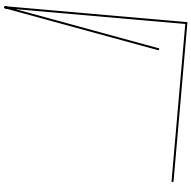

10)

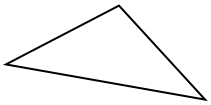

11)

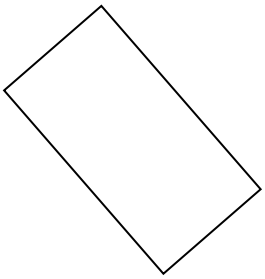

12)

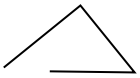

13)

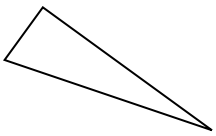

14)

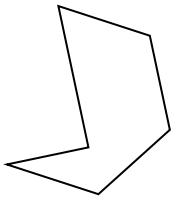

15)

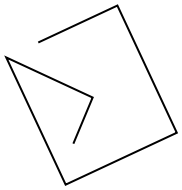

Ответы

1. _____
2. _____
3. _____
4. _____
5. _____
6. _____
7. _____
8. _____
9. _____
10. _____
11. _____
12. _____
13. _____
14. _____
15. _____

1-10	93	87	80	73	67	60	53	47	40	33
11-15	27	20	13	7	0					

Определение фигур

Имя: Ключ к правильным ответам

Определите, какая фигура изображена перед нами.

1) 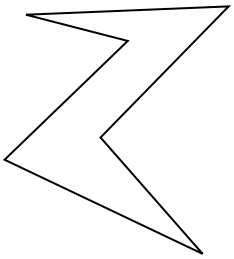

2) 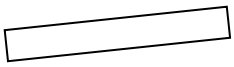

3) 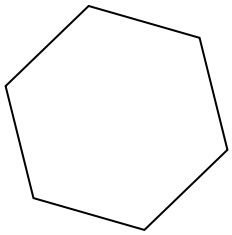

4) 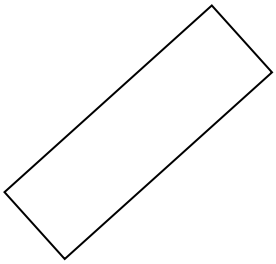

5) 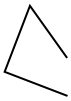

6) 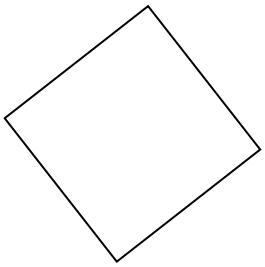

7) 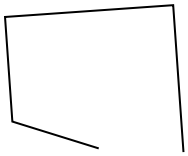

8) 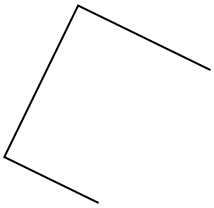

9) 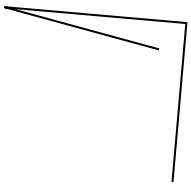

10) 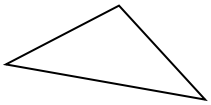

11) 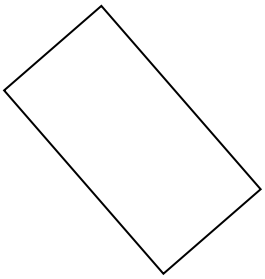

12) 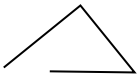

13) 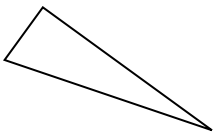

14) 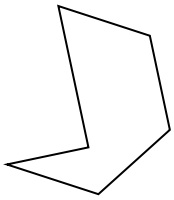

15) 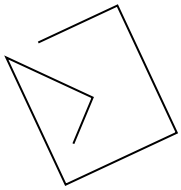

Ответы

1. шестиугольник
2. прямоугольник
3. шестиугольник
4. прямоугольник
5. другая
6. квадрат
7. другая
8. другая
9. другая
10. треугольник
11. прямоугольник
12. другая
13. треугольник
14. шестиугольник
15. другая

1-10	93	87	80	73	67	60	53	47	40	33
11-15	27	20	13	7	0					