Заполнение числовой прямой Имя:

Заполните пропуски на числовой прямой. Инкремент каждой прямой равен 1.

1)

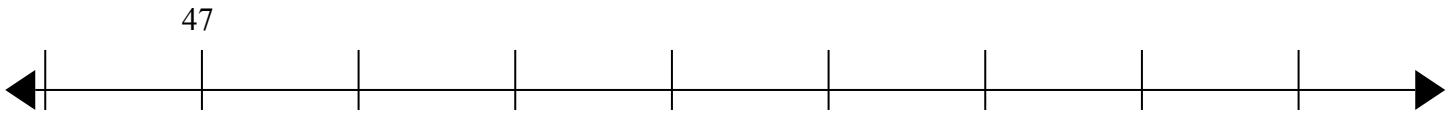

2)

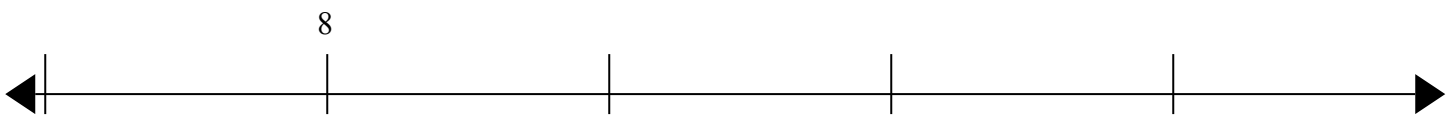

3)

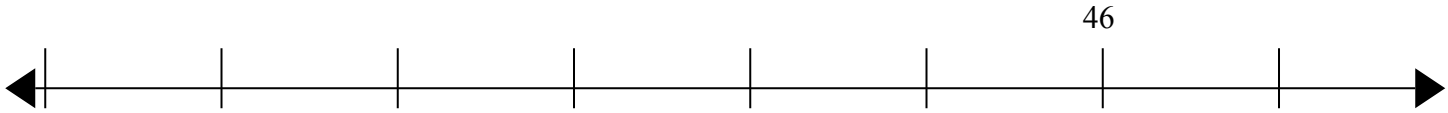

4)

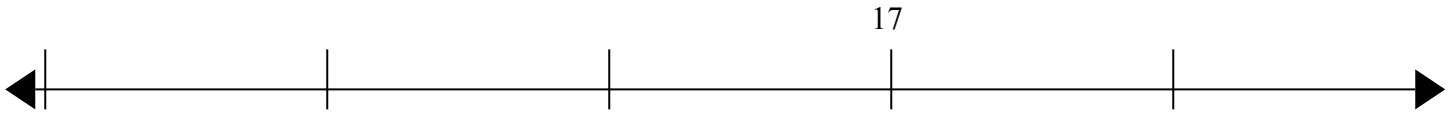

5)

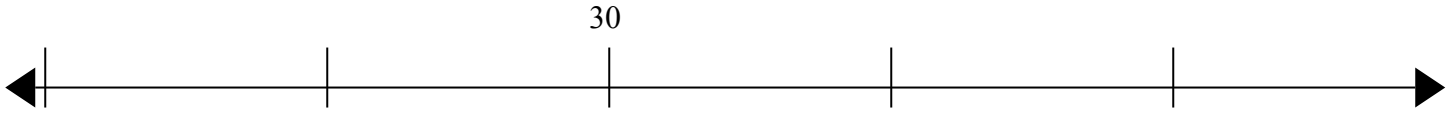

6)

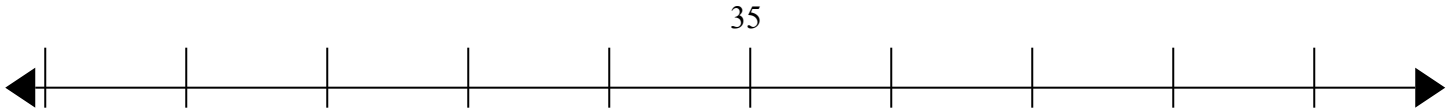

7)

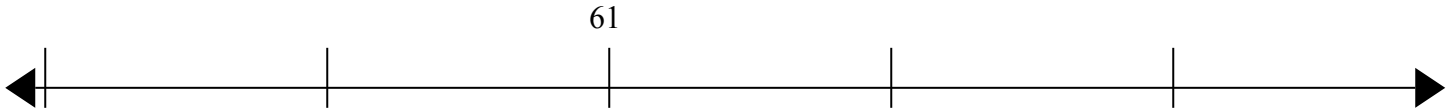

8)

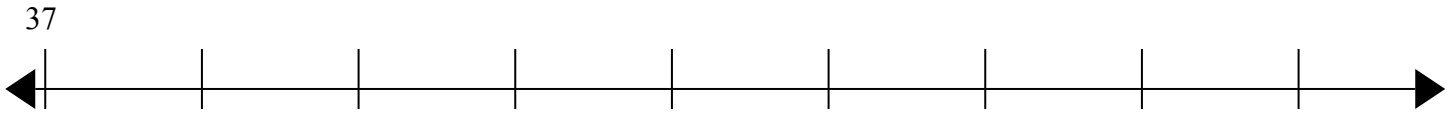

9)

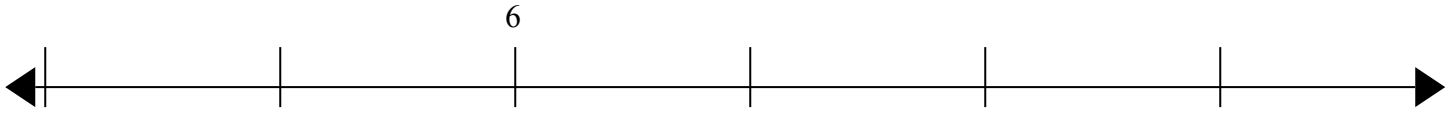

10)

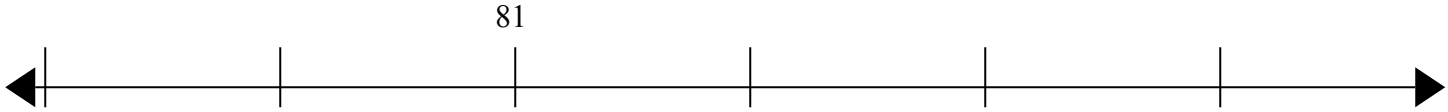

1-10	90	80	70	60	50	40	30	20	10	0

Заполнение числовой прямой Имя: **Ключ к правильным ответам**

Заполните пропуски на числовой прямой. Инкремент каждой прямой равен 1.

1) 46 47 48 49 50 51 52 53 54

2) 7 8 9 10 11

3) 40 41 42 43 44 45 46 47

4) 14 15 16 17 18

5) 28 29 30 31 32

6) 30 31 32 33 34 35 36 37 38 39

7) 59 60 61 62 63

8) 37 38 39 40 41 42 43 44 45

9) 4 5 6 7 8 9

10) 79 80 81 82 83 84

1-10	90	80	70	60	50	40	30	20	10	0